GEOMETRINIŲ FIGŪRŲ ŠALYJE.

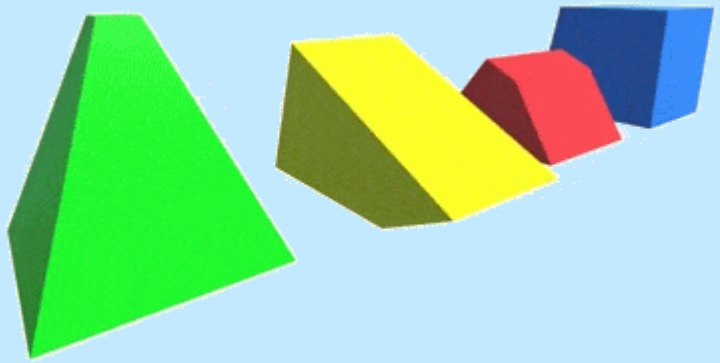

Kauno lopšelis- darželis „Liepaitė“
Parengė: Rasa Barvainienė
Aistė Guobė

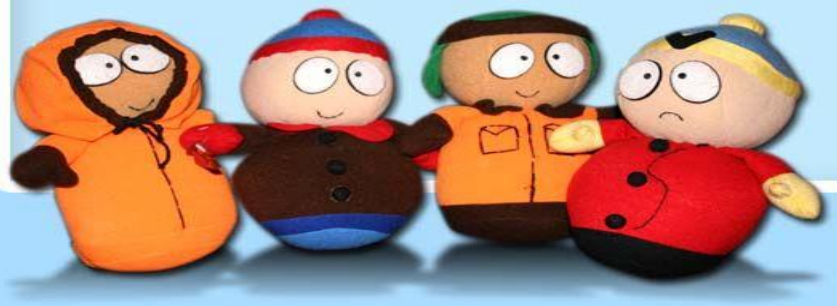

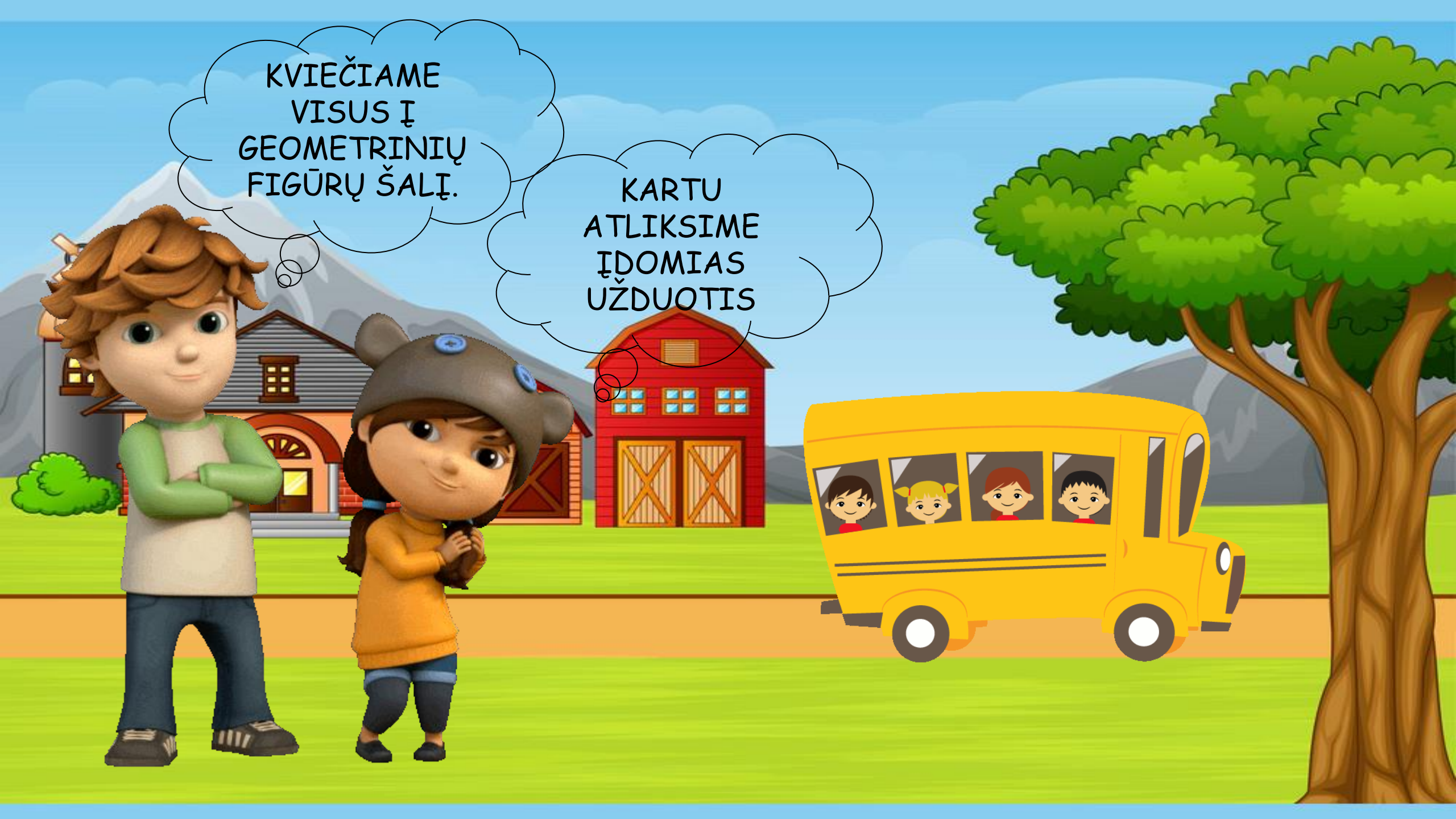
KVIEČIAME VISUS Į GEOMETRINIŲ FIGŪRŲ ŠALĮ.
KARTU ATLIKSIME ĮDOMIAS UŽDUOTIS

SUSKAIČIUOK IR PARAŠYK, KIEK YRA ŠIŲ SPALVŲ TRIKAMPIŲ.

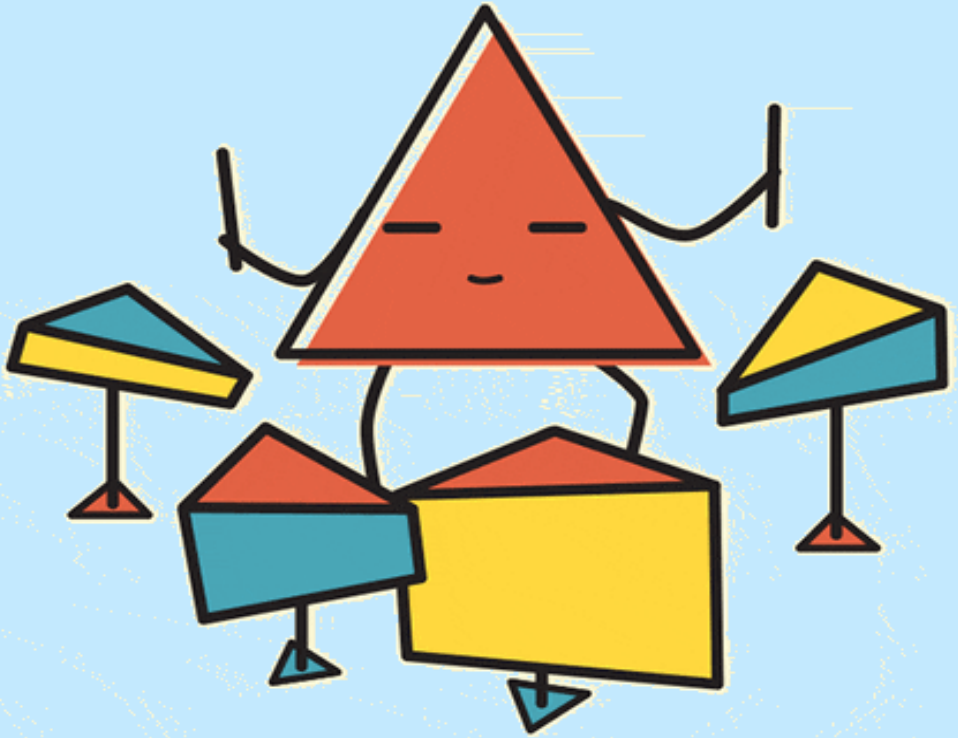

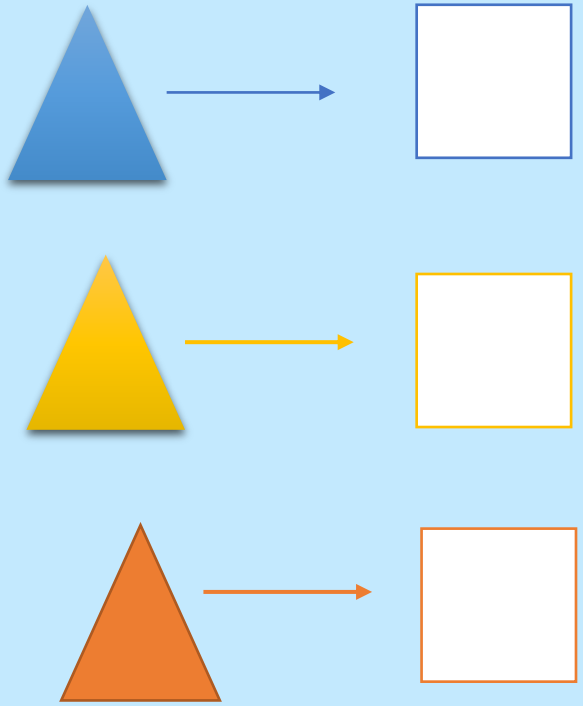

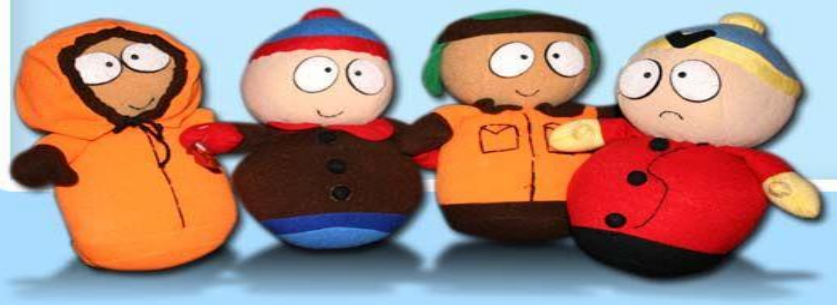

LAVINK RANKYTĘ

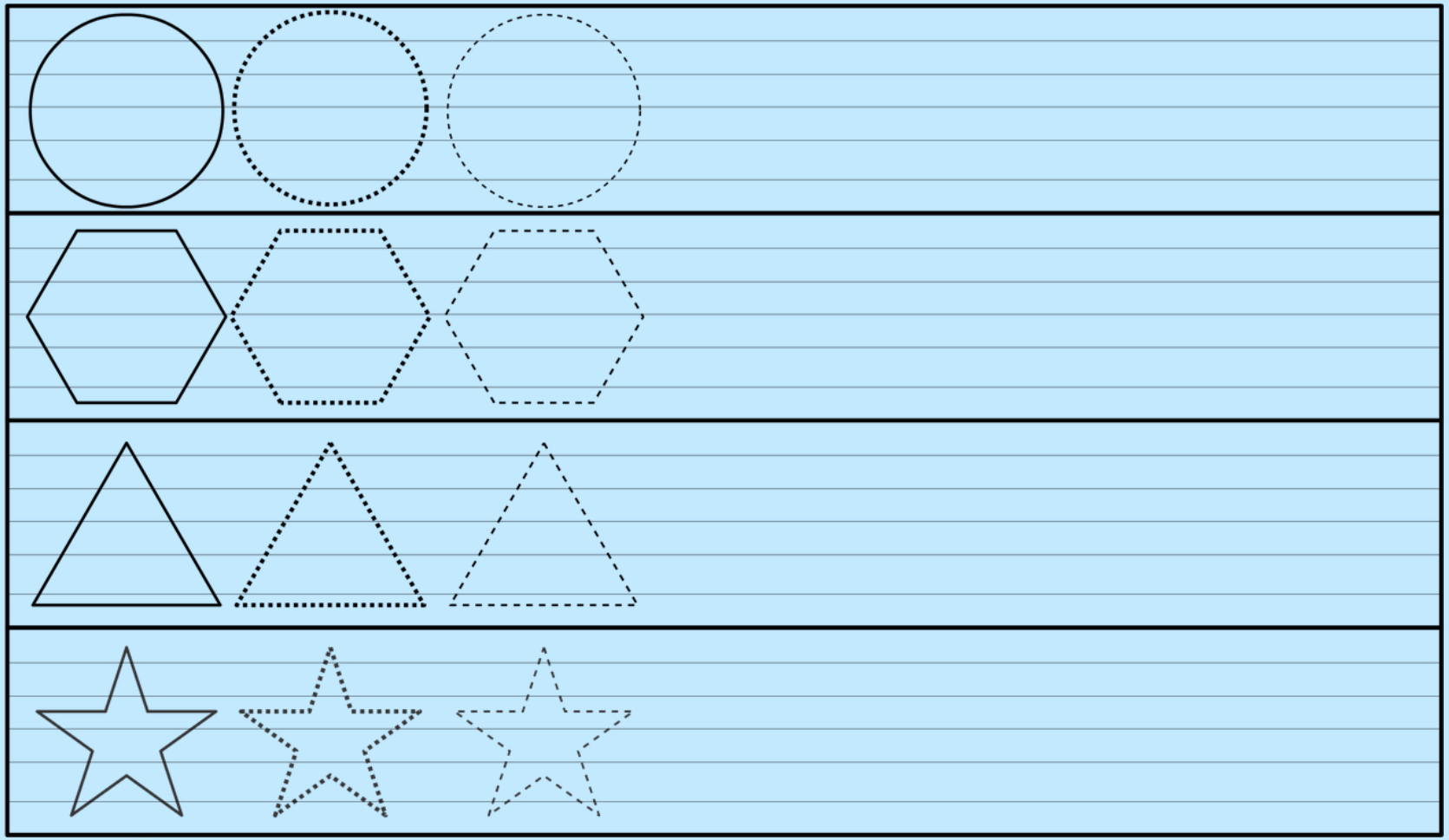

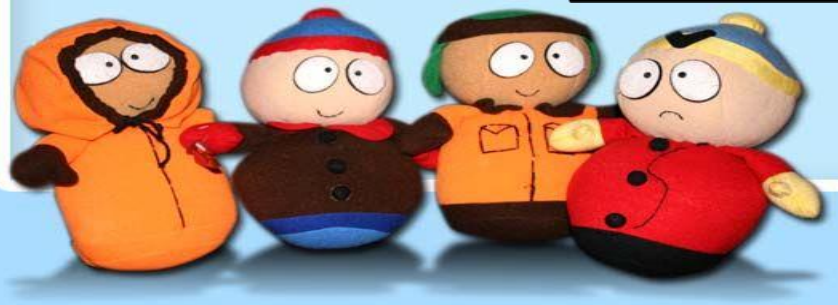

SUSKAIČIUOK GEOMETRINES FIGŪRAS, PASIRINK TINKAMĄ ATSAKYMĄ.

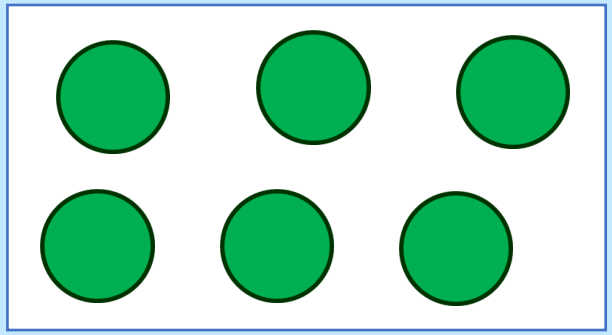

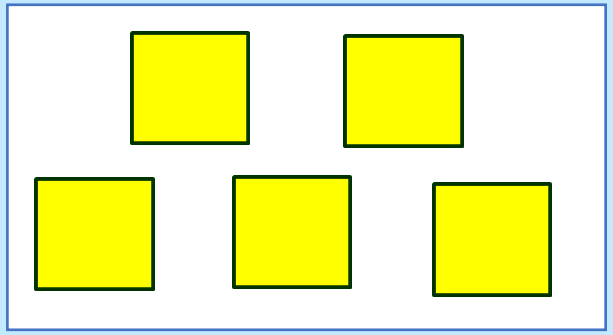

7

8

3

5

6

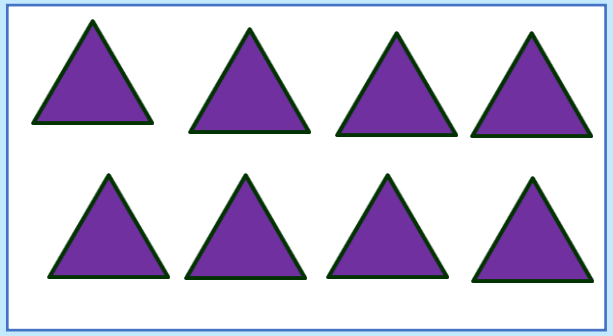

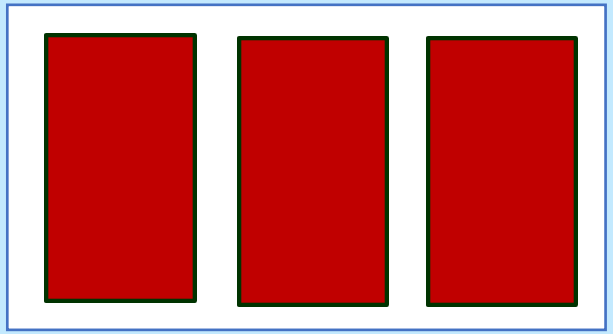

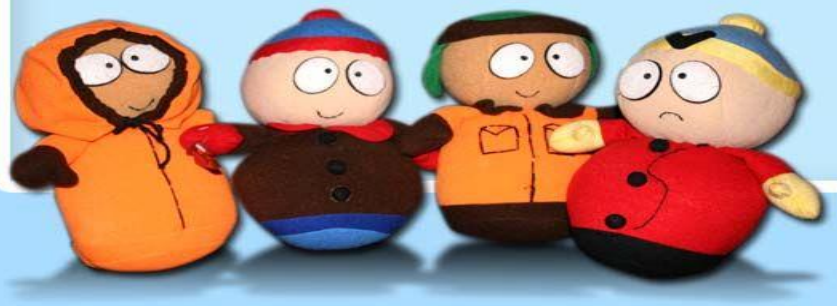

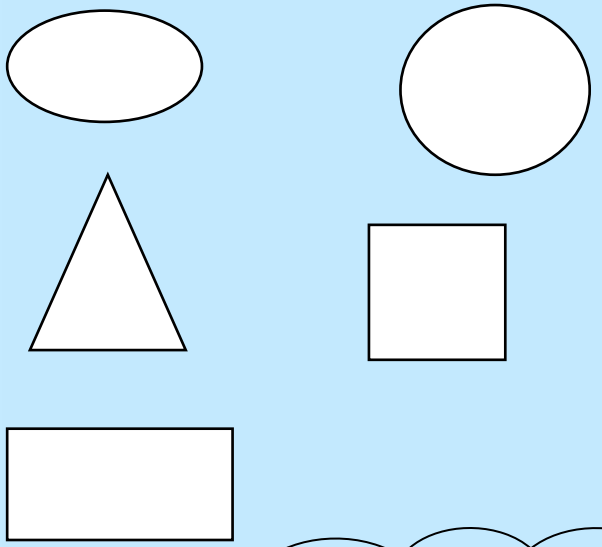

PASIRINK VIENĄ ŽMOGELIUKĄ IR SUSKAIČIUOK IŠ KOKIŲ FIGŪRŲ JIS NUPIEŠTAS.

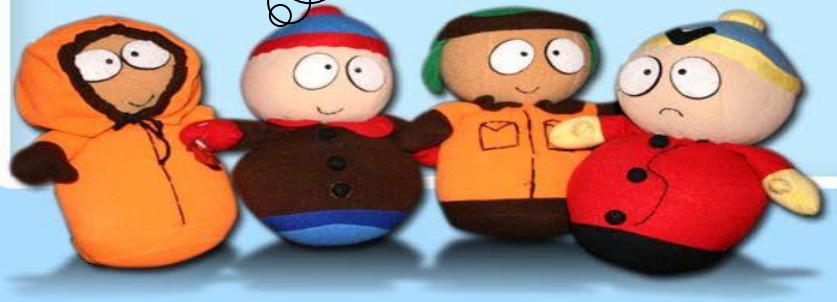

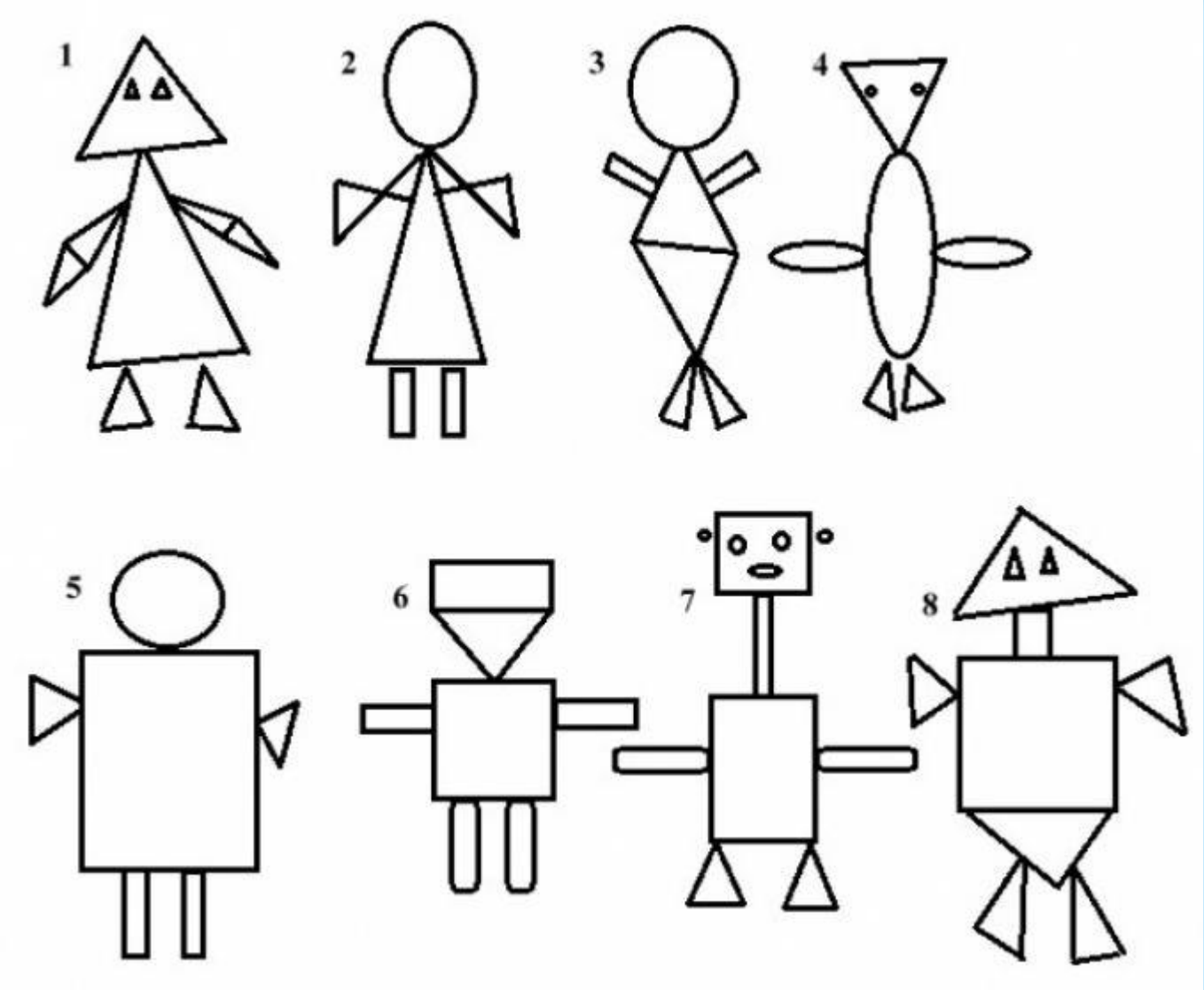

IŠ KOKIŲ GEOMETRINIŲ FIGŪRŲ SUDARYTI ŠIE PAVEIKSLĖLIAI?

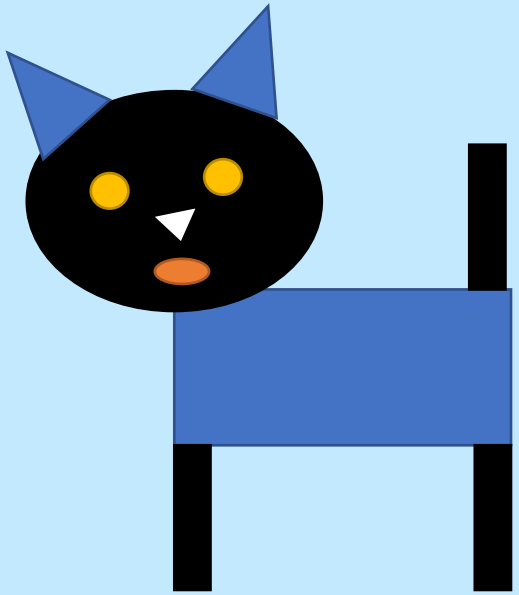

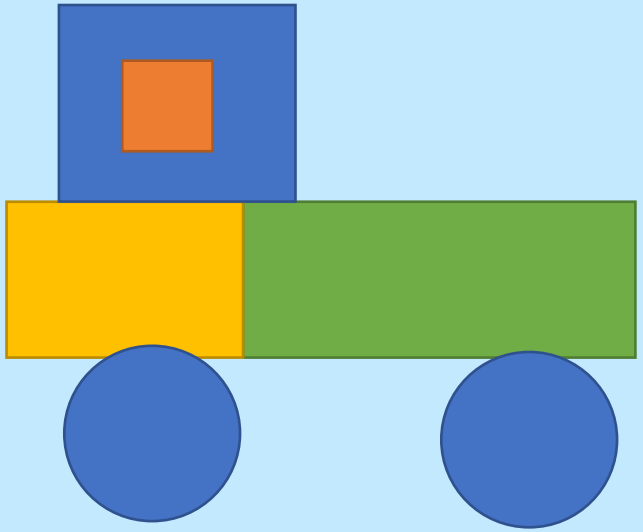

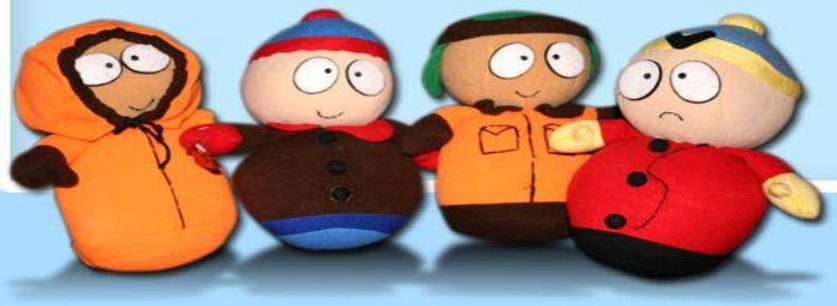

KO TRŪKSTA DRAMBLIUI? IŠ KOKIŲ GEOMETRINIŲ FIGŪRŲ GALĖTUM JĄ NUPIEŠTI ?

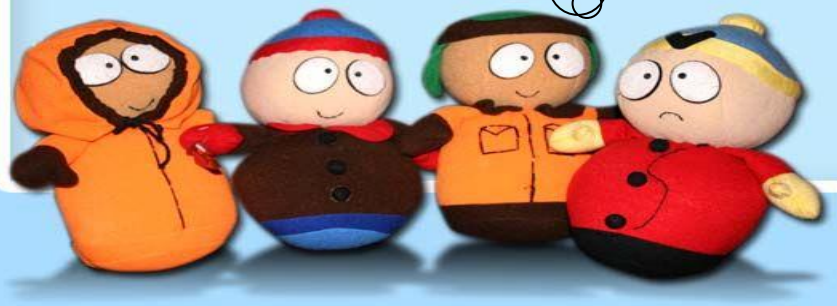

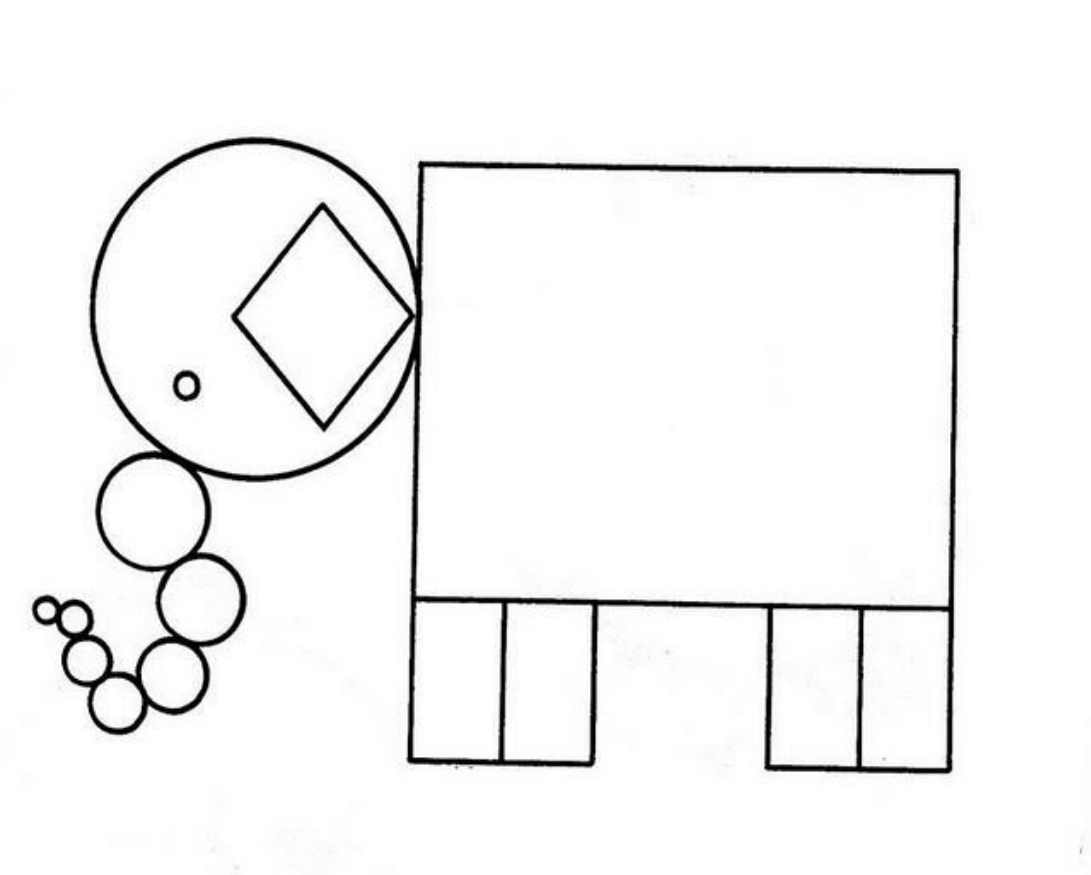

PABAIK PIEŠTI DRAMBLĮ IR JĮ NUSPALVINK.

SUGRUPUOK PO 3

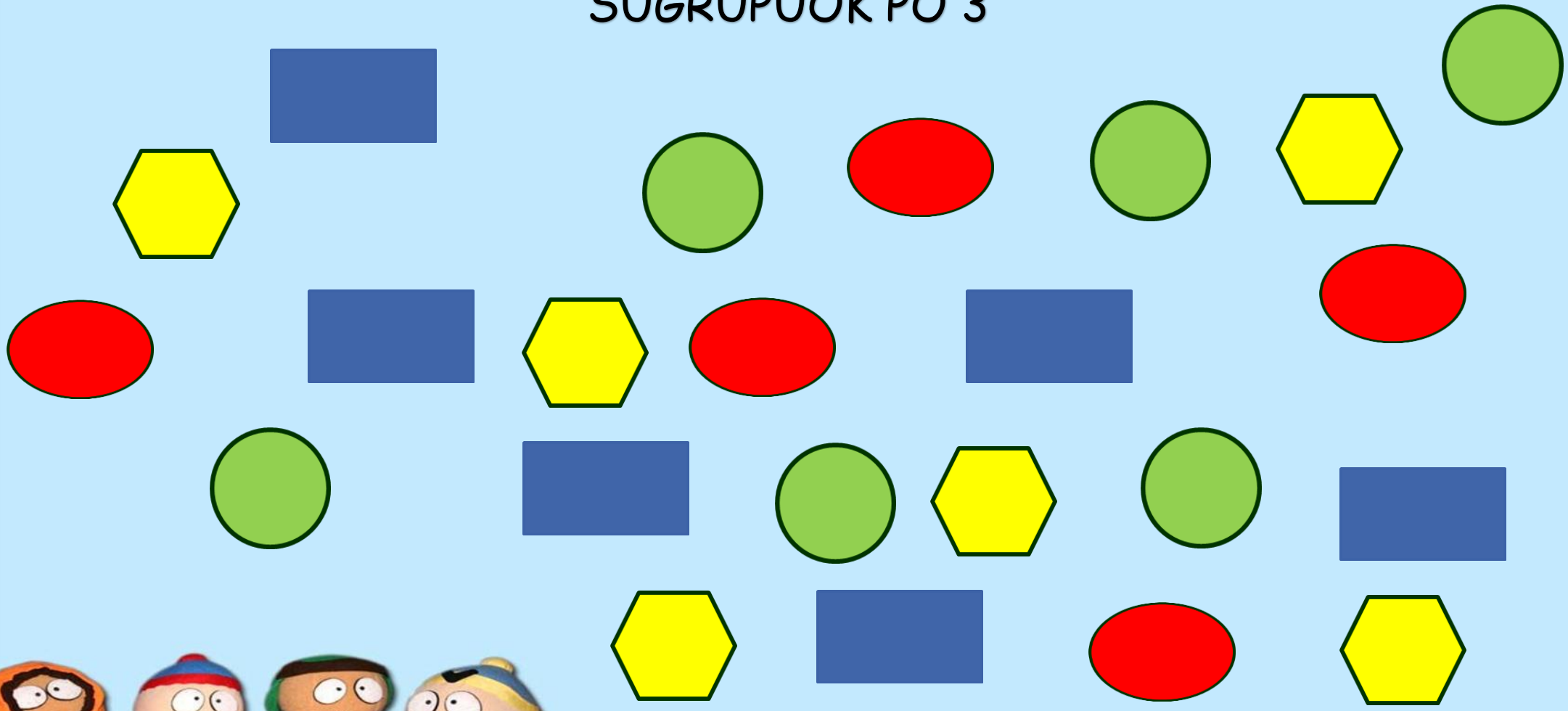

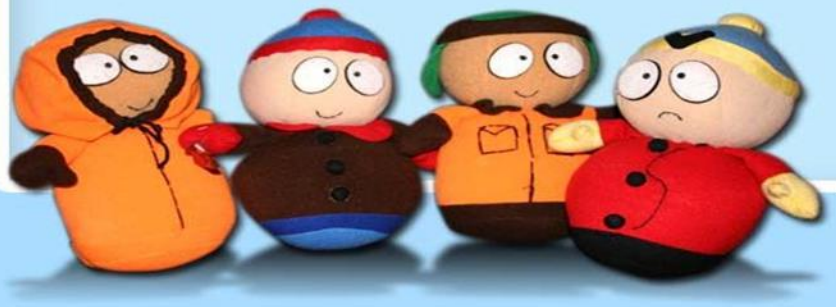

KOKIAS FIGŪRAS PRIMENA ŠIE SAUSAINIAI ? SAUSAINIUS NUSPALVINK.

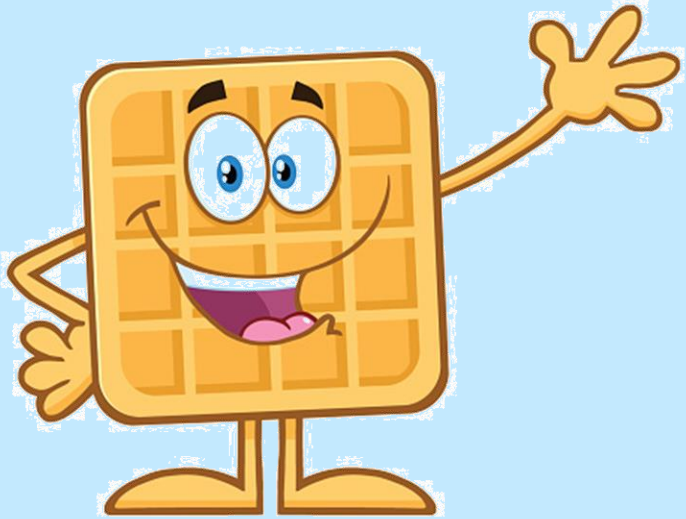

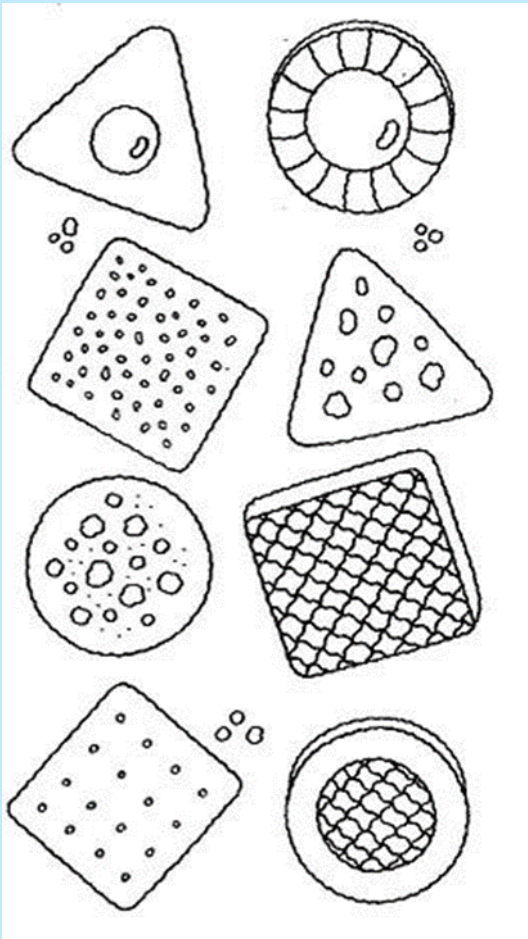

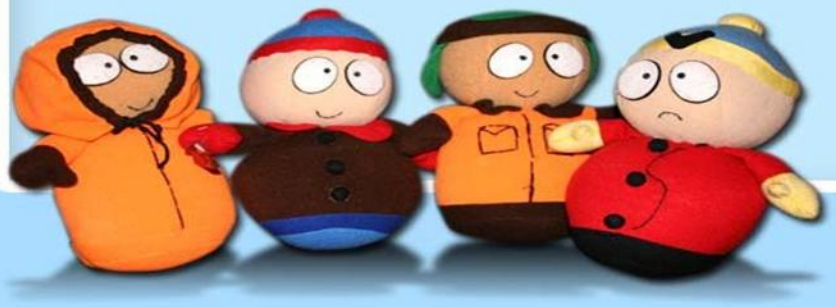

PRATĘSK GEOMETRINIŲ FIGŪRŲ SEKĄ.

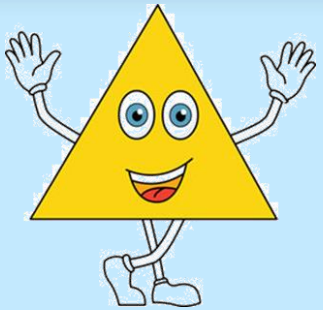

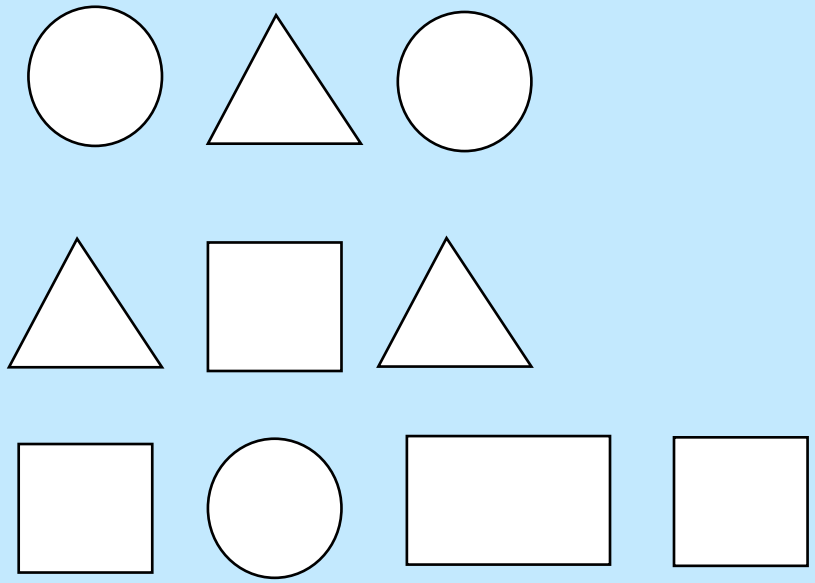

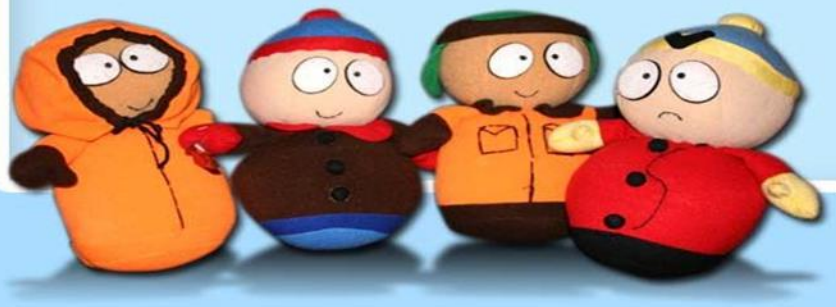

KOKIA TAI GEOMETRINĖ FIGŪRA? NUPIEŠK JĄ.

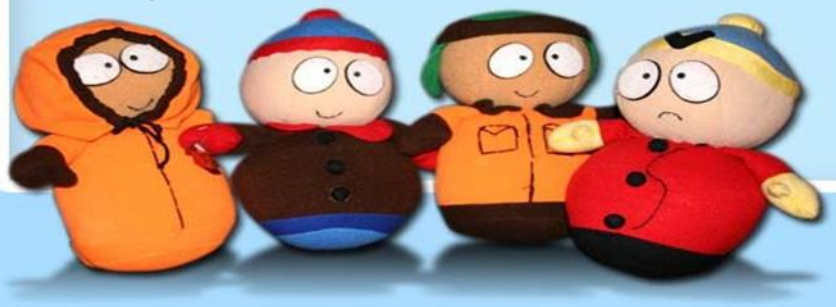

TURI TRIS KAMPUS.

TRIS KRAŠTINES.

KIEK KAMPŲ TURI ŠIOS GEOMETRINĖS FIGŪROS ?

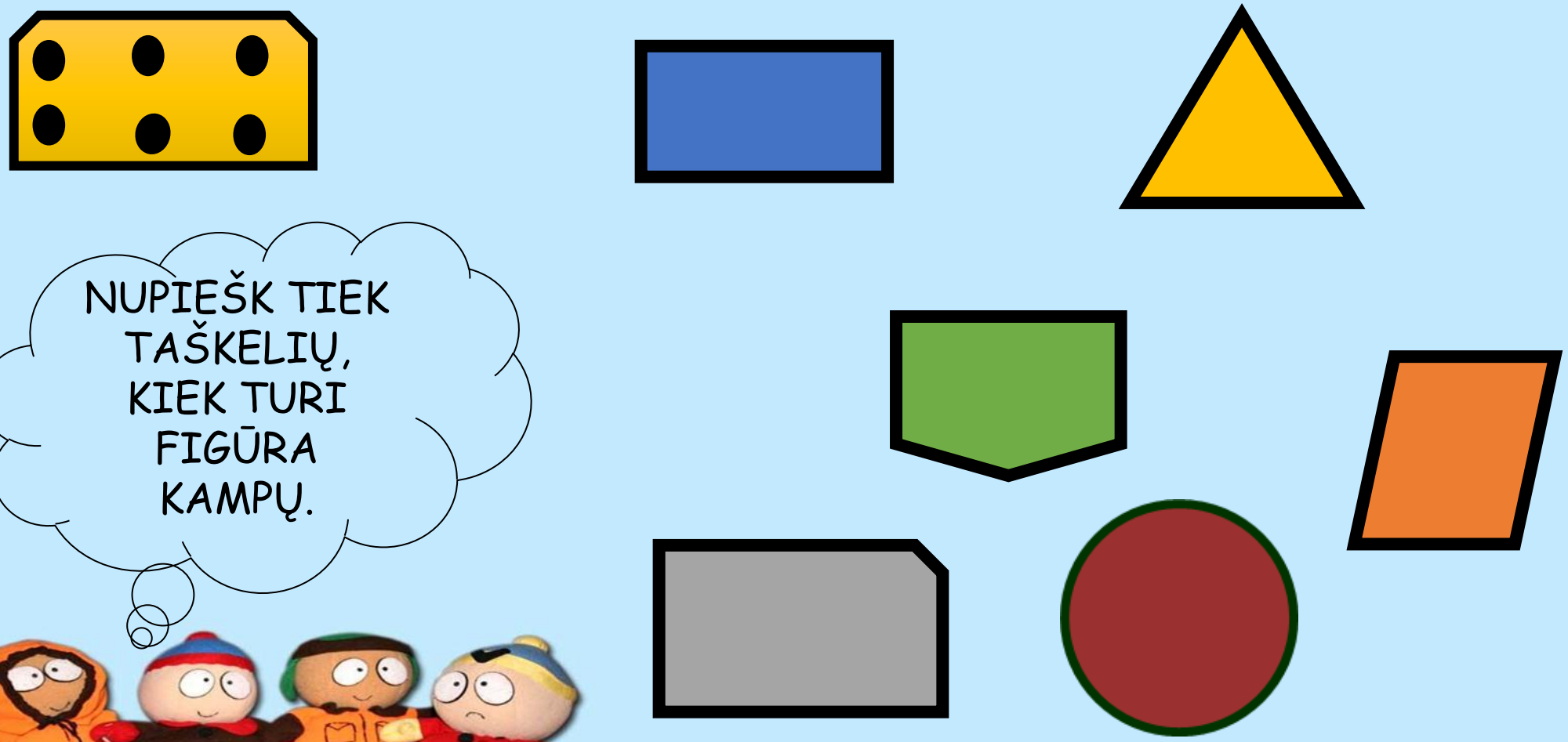

NUPIEŠK TIEK TAŠKELIŲ, KIEK TURI FIGŪRA KAMPŲ.

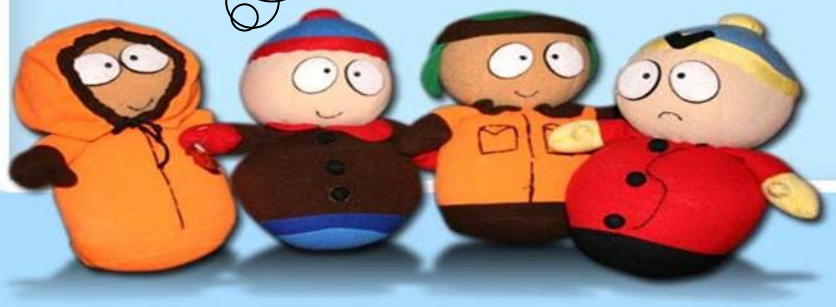

SUDARYK DIAGRAMĄ.

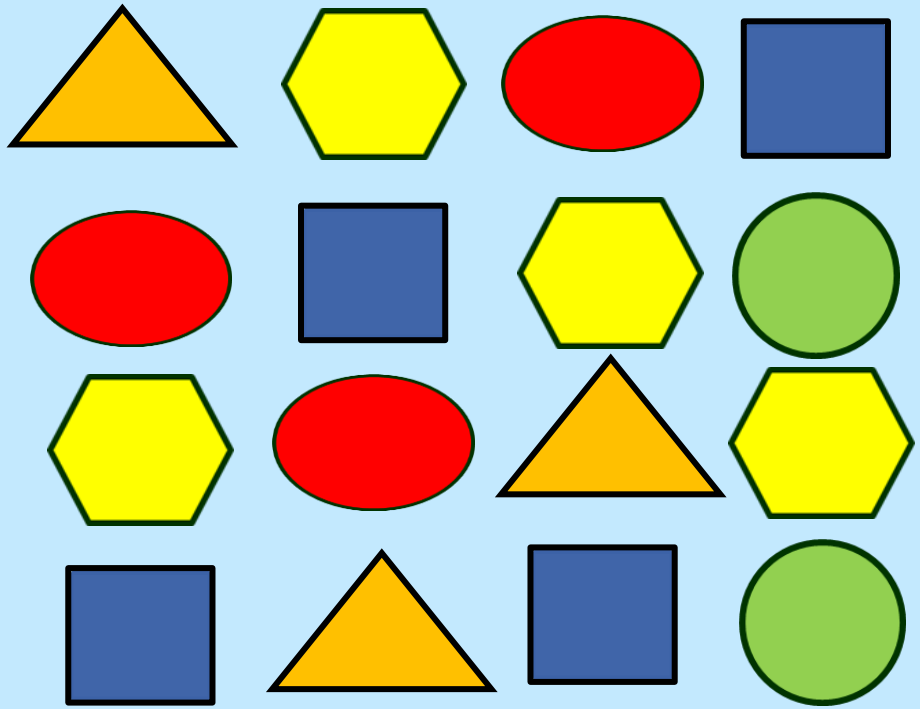

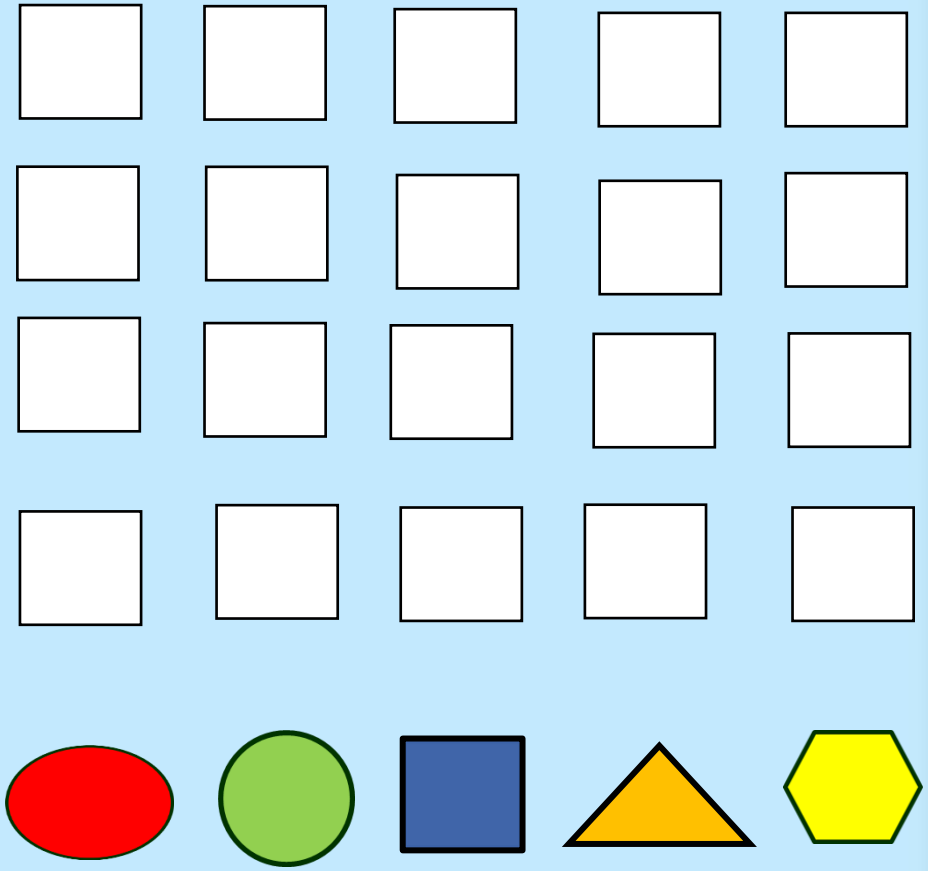

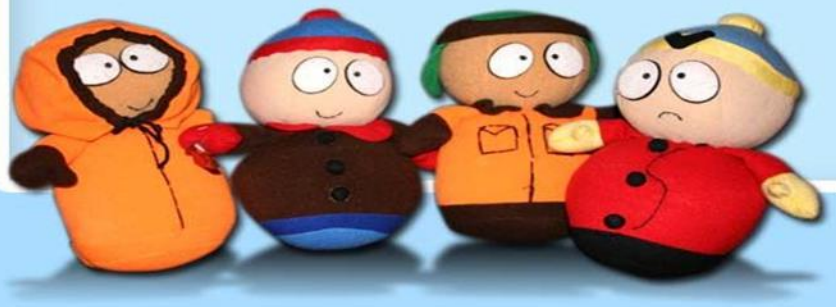

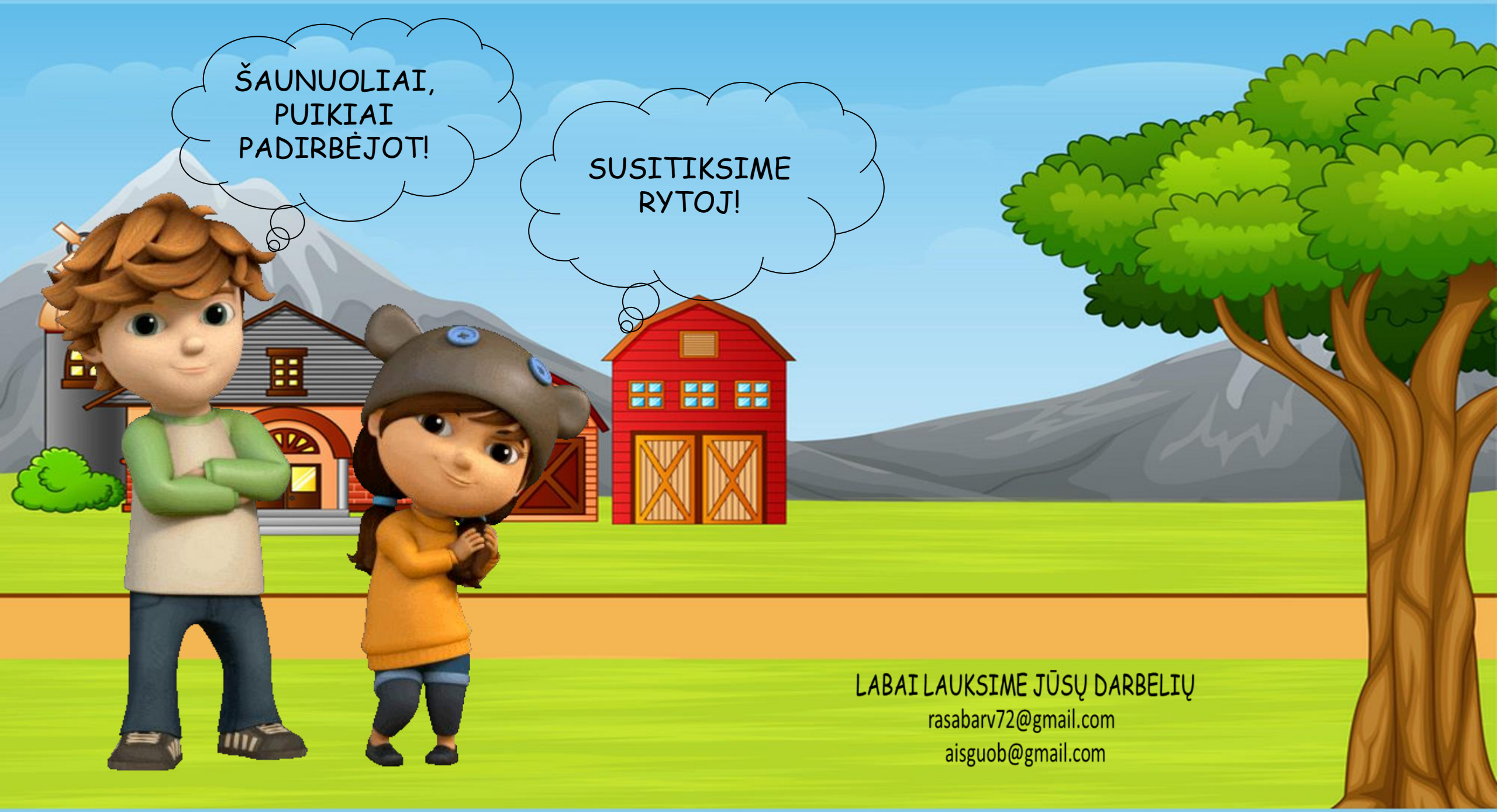

LABAI LAUKSIME JŪSŲ DARBELIŲ

rasabarv72@gmail.com
aisguob@gmail.com