VABALAI-MŪSŲ DRAUGAI

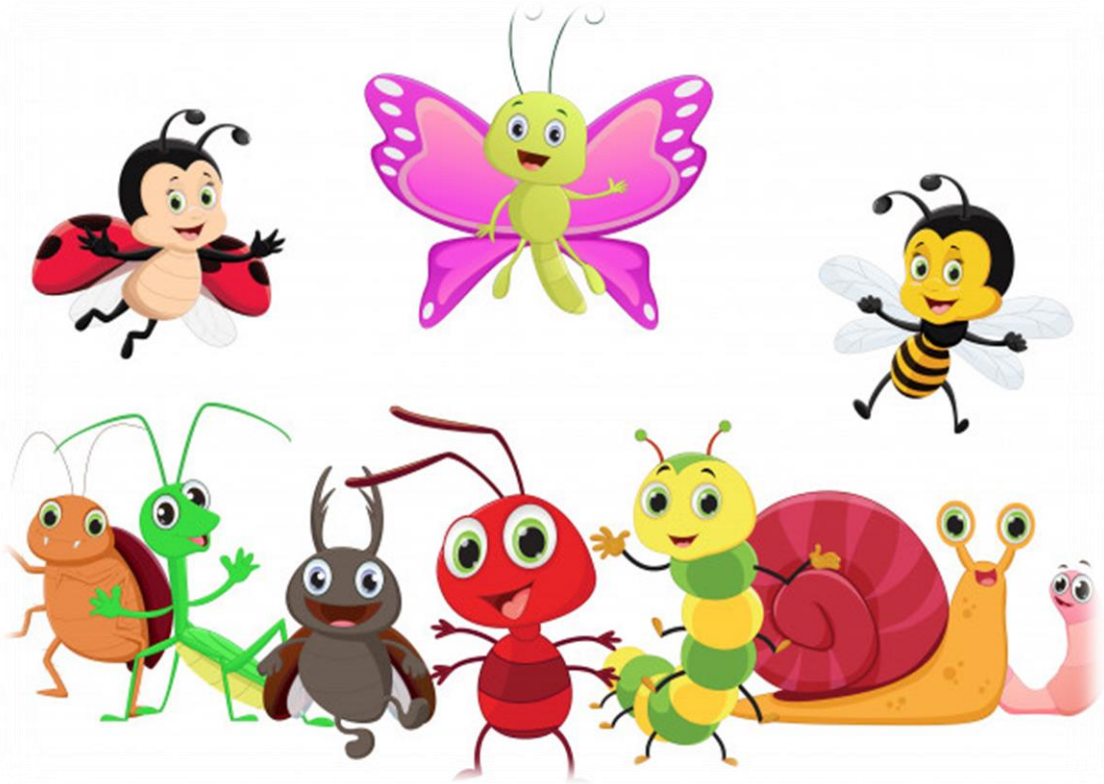

Kauno lopšelis- darželis „Liepaitė“

Parengė: Aistė Guobė

Rita Pūtvienė

SVEIKI VAIKAI. ESU BITĖ DARBŠTUOLYTĖ. AR GALĖTUMĖTE MAN PADĖTI SUSKAIČIUOTI, KIEK GĖLYČIŲ ŠIOJE PIEVOJE JAU APLANKIAU?
GAL SUTIKSITE KARTU SU MANIMI ATLIKTI DAR KELIS DARBELIUS?
TADA PIRMYN!

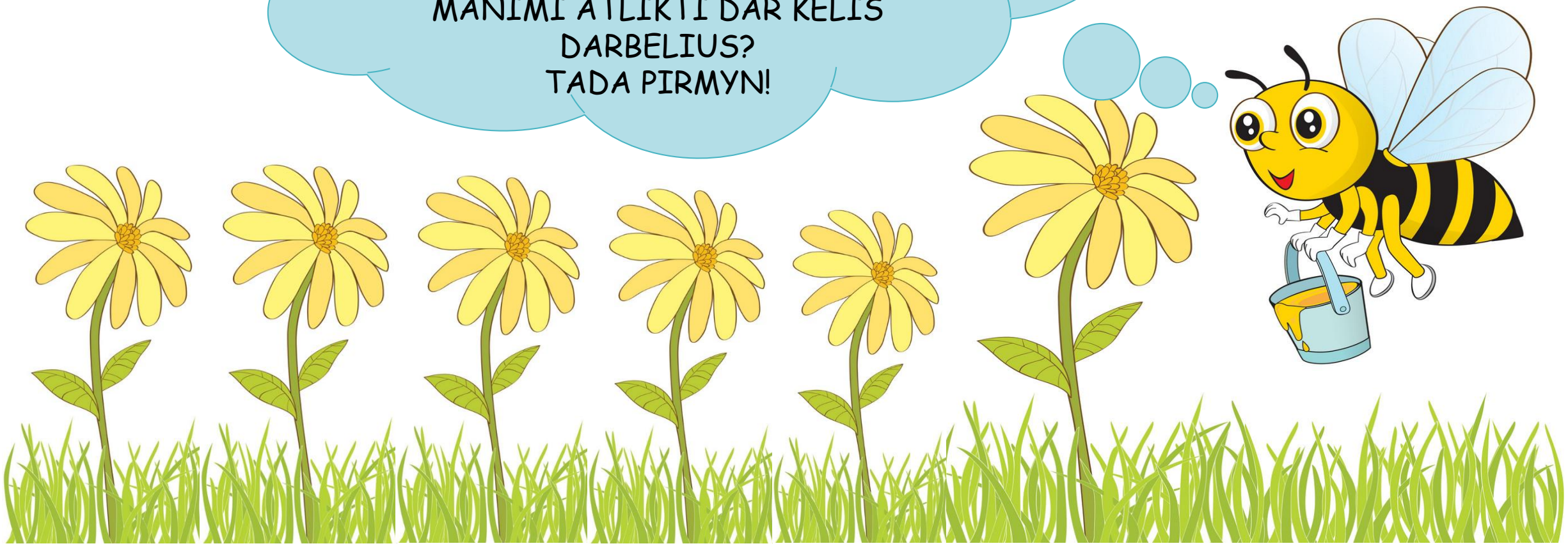

KIEK BIČIŲ EINA Į KAIRĘ PUSĘ?

KIEK BIČIŲ EINA Į DEŠINĘ PUSĘ?

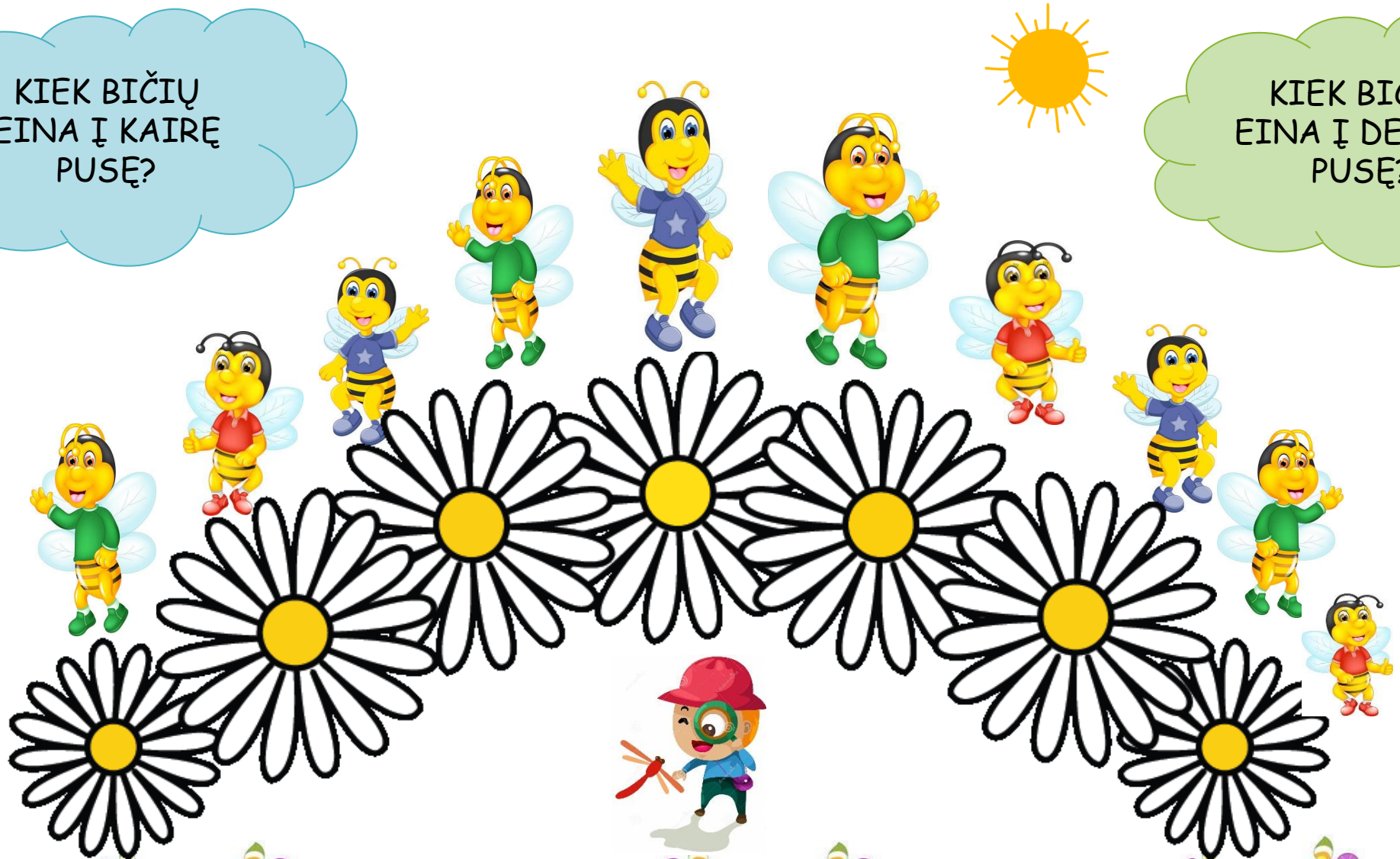

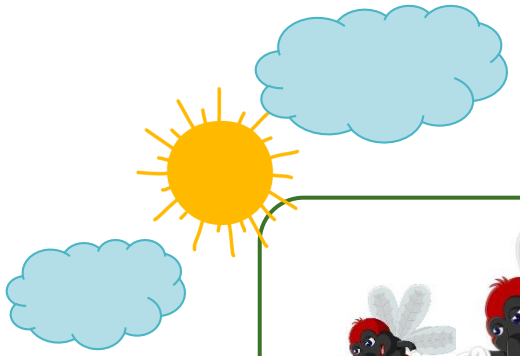

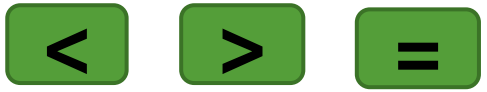

PAMĖGINK TEISINGAI ĮRAŠYTI ŽENKLUS.

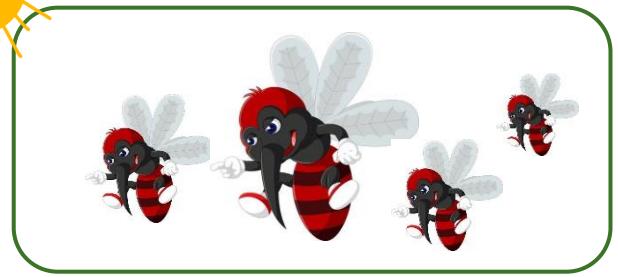

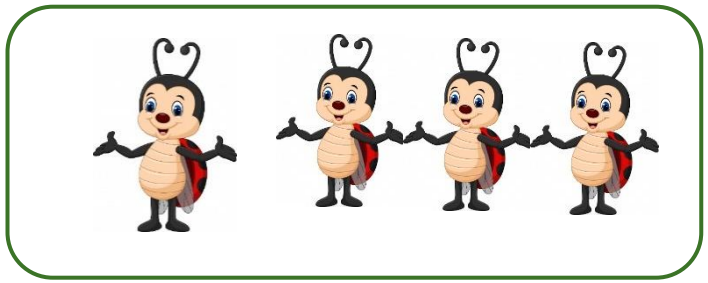

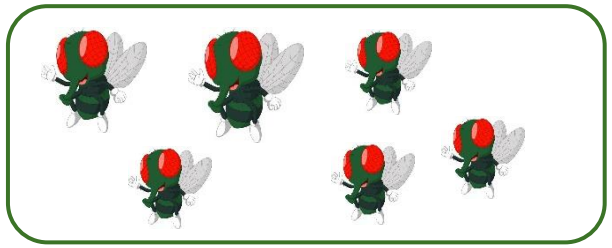

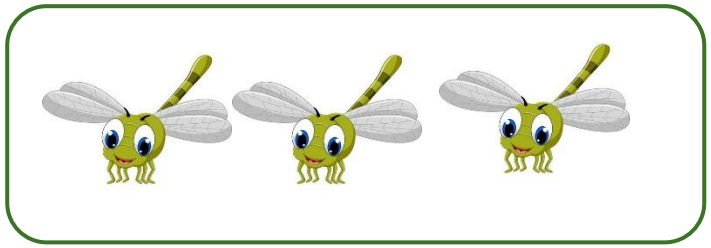

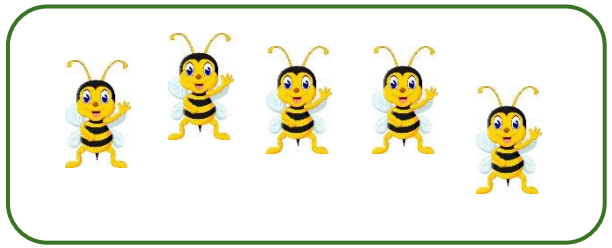

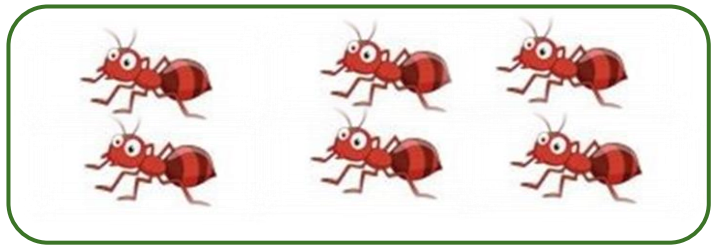

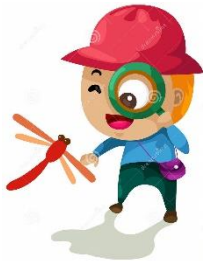

SURASK ŠIŲ PIEŠINĖLIŲ ŠEŠĖLIUS.

ĮVARDINK VISUS VABZDŽIUS.

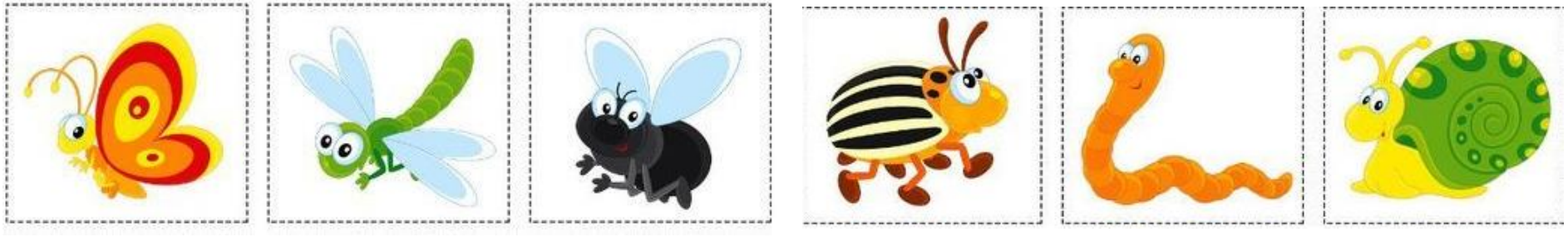

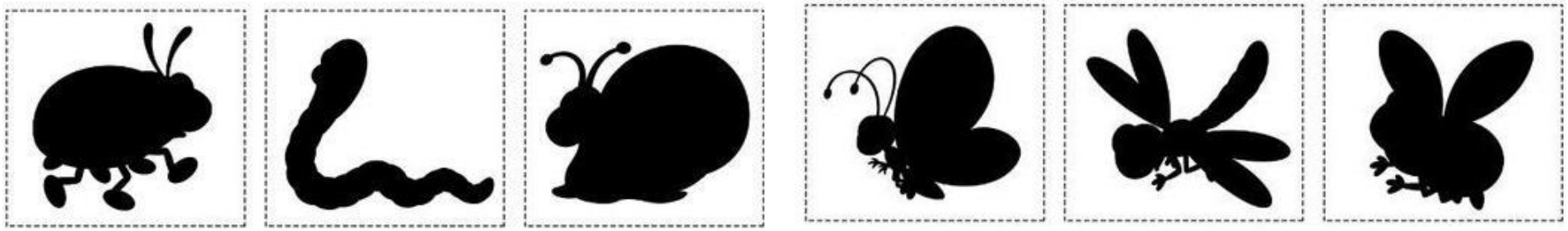

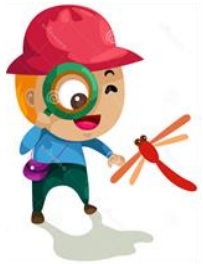

SUSIKAUPK IR ATLIK SUDĖTIES VEIKSMUS.

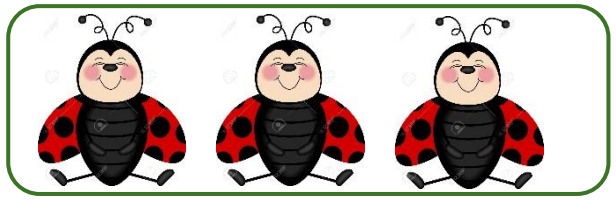

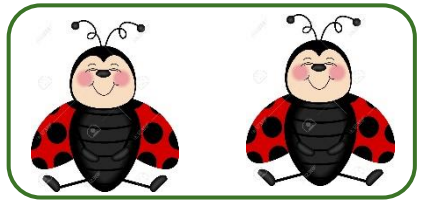

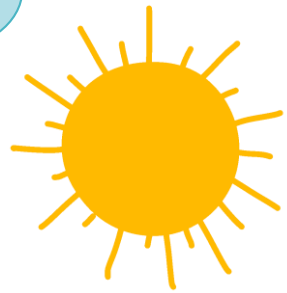

\+ =

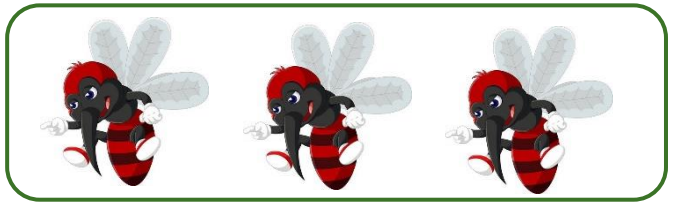

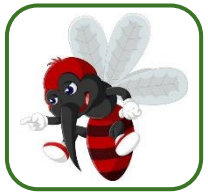

\+ =

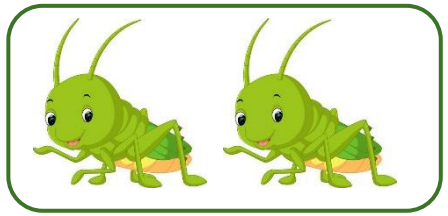

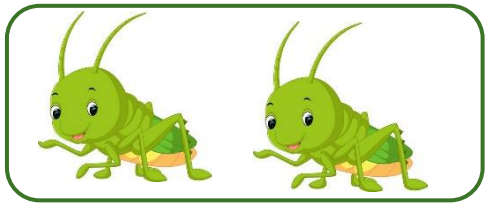

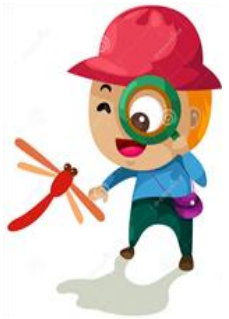

\+ =

ŠĮ UŽDUOTIS YRA NELENGVA, BET PAMĖGINK, GAL TAU PAVYKS.

ATLIKĘS SUDĖTIES VEIKSMUS, NUSPALVINK KIRMELYTES.

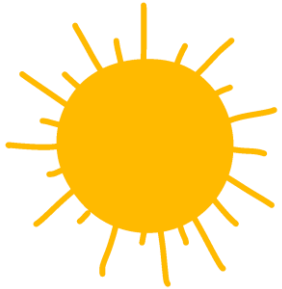

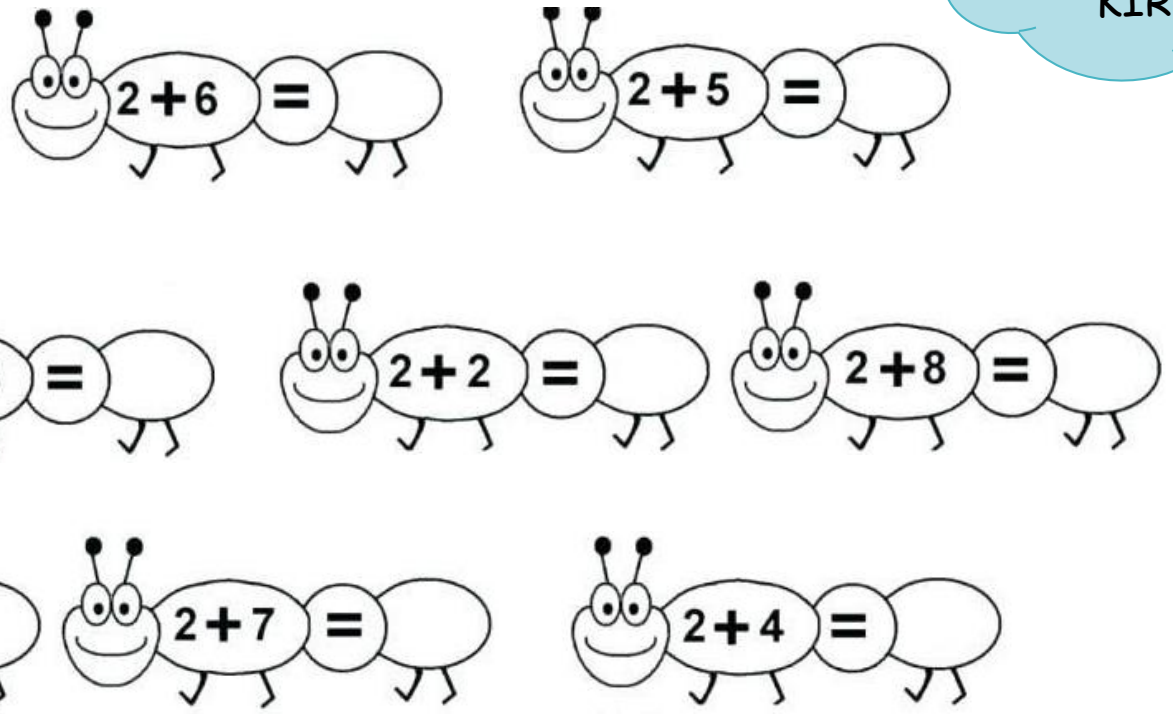

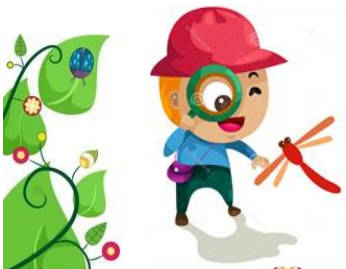

SUSKAIČIUOK IR PASAKYK, IŠ KELIŲ SKIEMENŲ SUDARYTI ŠIE ŽODŽIAI.

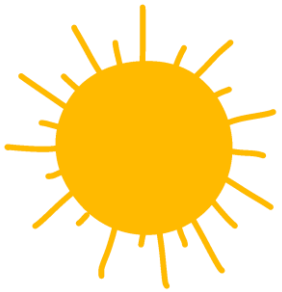

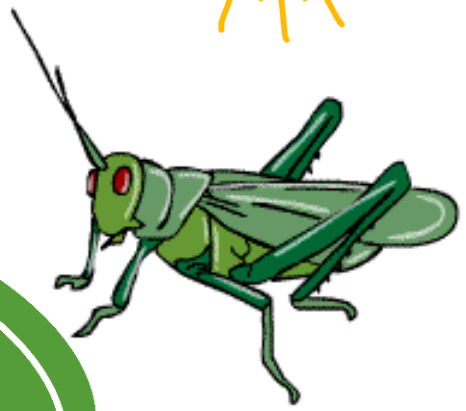

TA-RA-KO-NAS

3 4 6 5

ŽIO-GAS

4 2 3

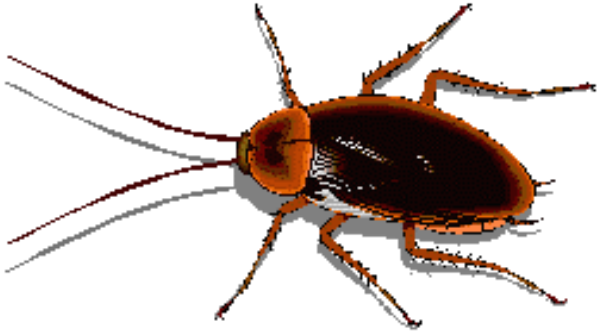

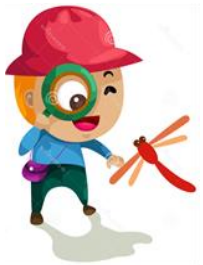

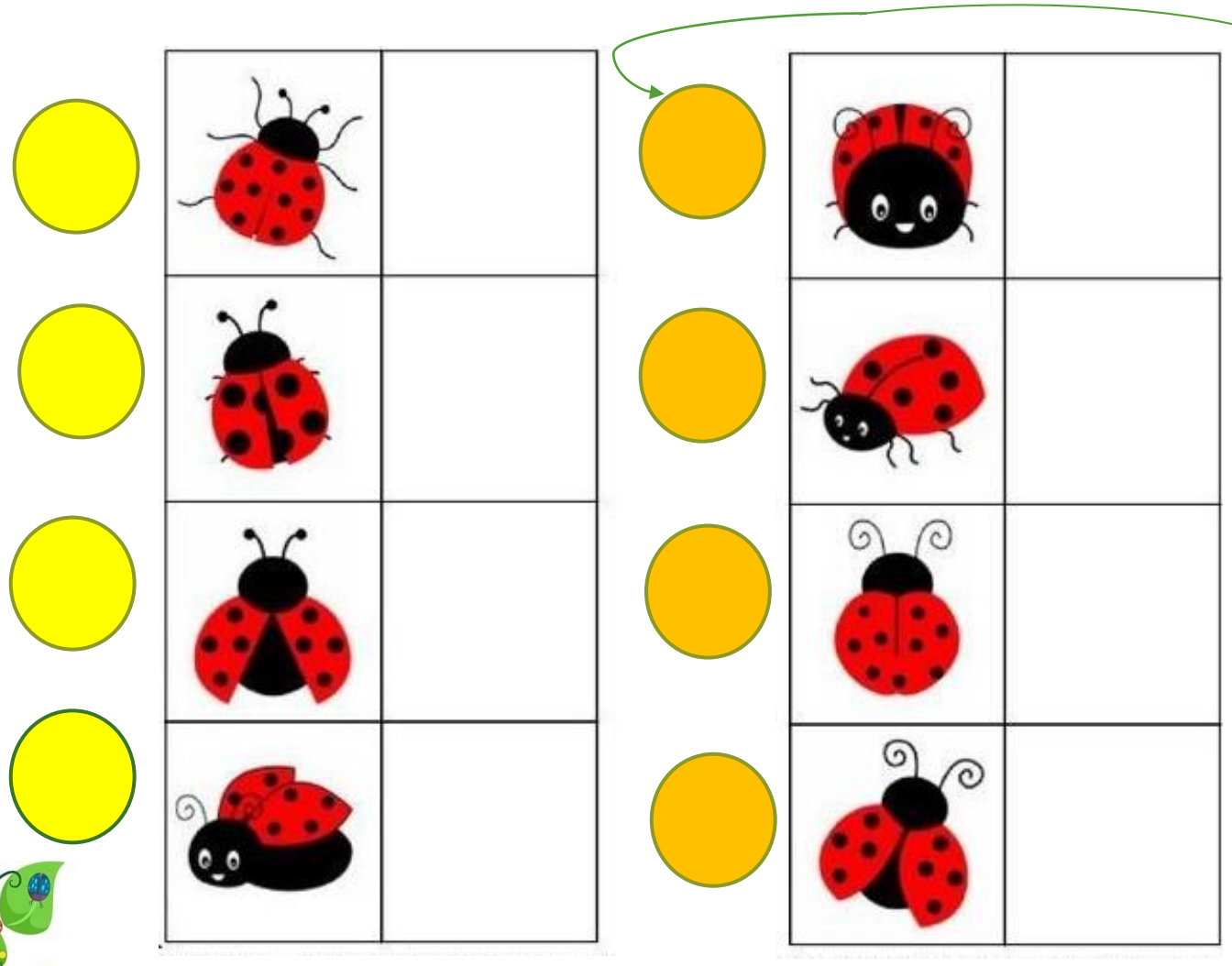

SUSKAIČIUOK TAŠKELIUS IR ĮRAŠYK.

ATSARGIAI ELKIS SU ŽIRKLĖMIS. IŠKIRPK IR SUKLIJUOK.

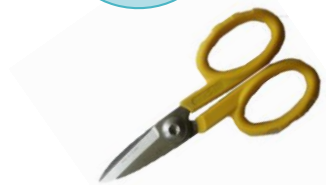

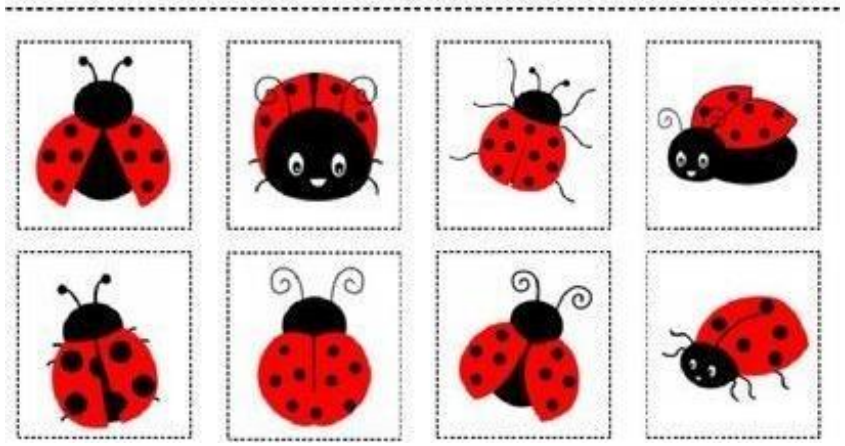

PAGALVOK IR PALAVINK RANKYTĘ.

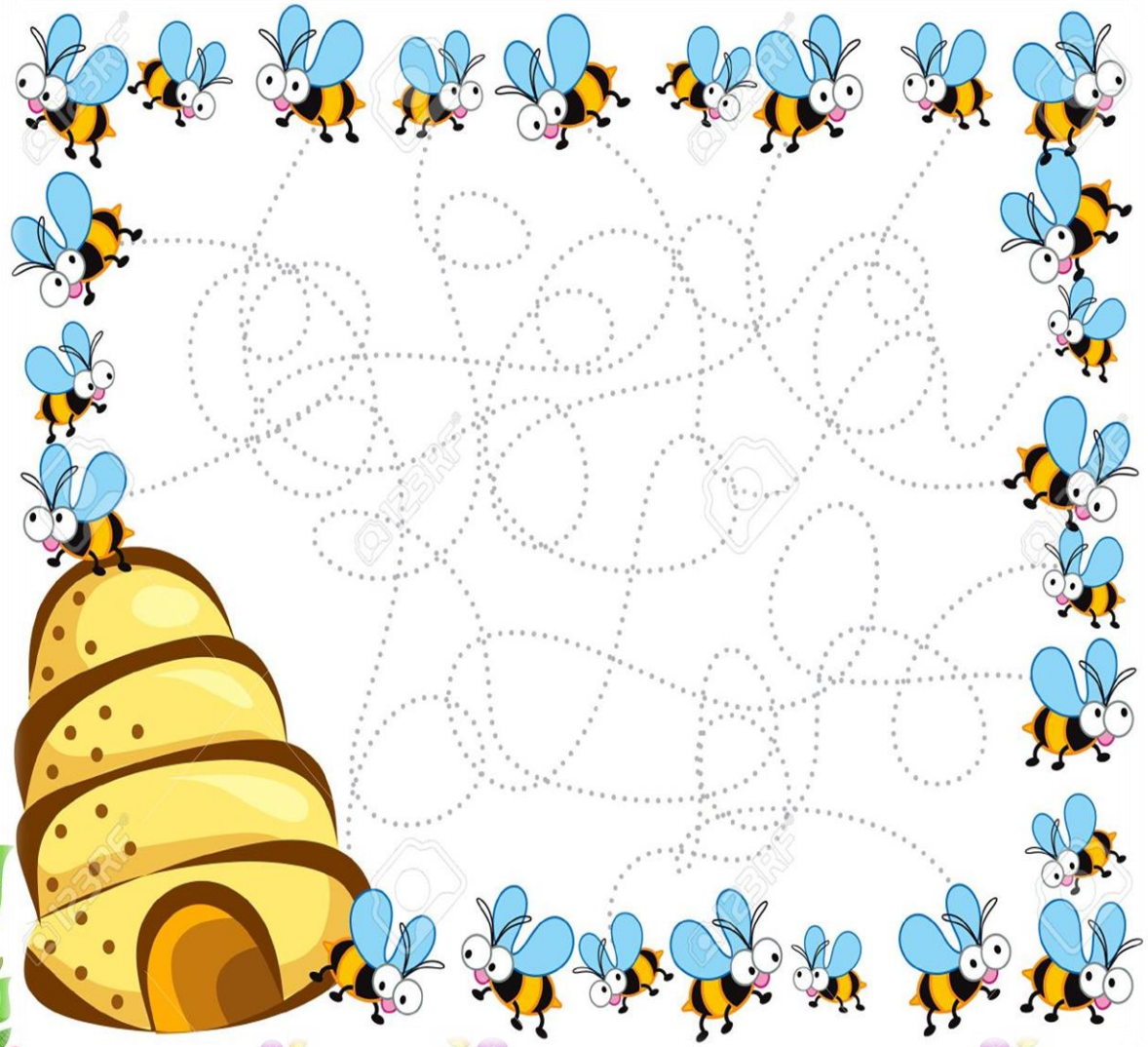

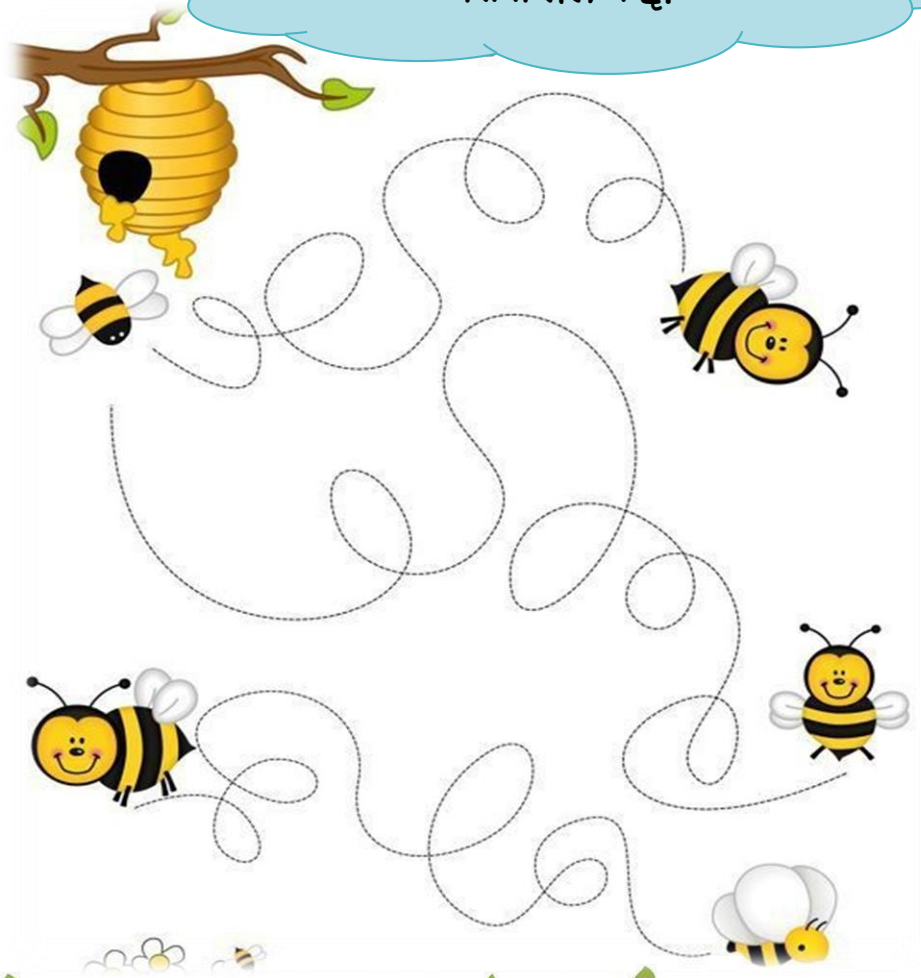

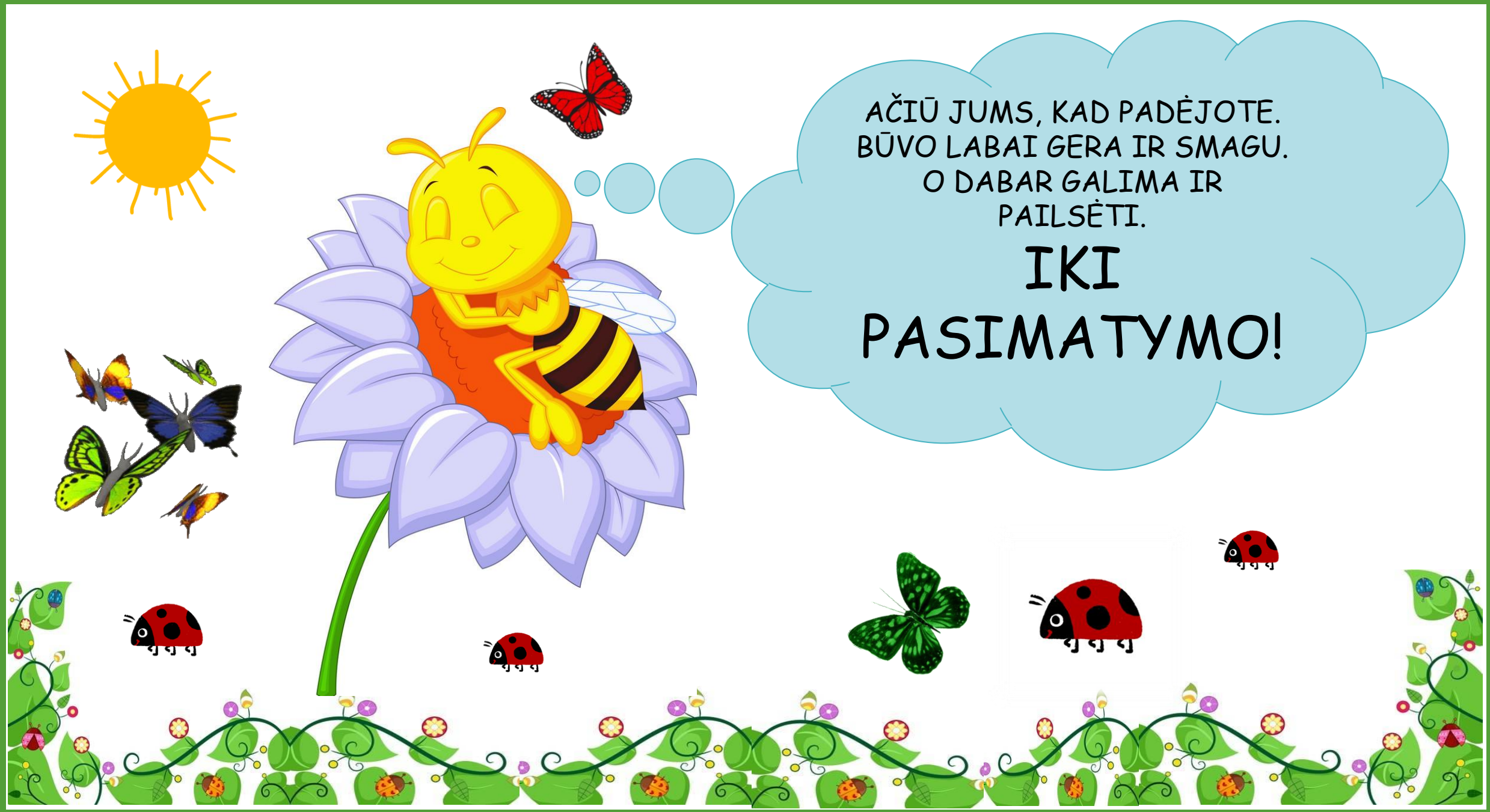
AČIŪ JUMS, KAD PADĖJOTE.
BŪVO LABAI GERA IR SMAGU.
O DABAR GALIMA IR
PAILSĖTI.
IKI
PASIMATYMO!