
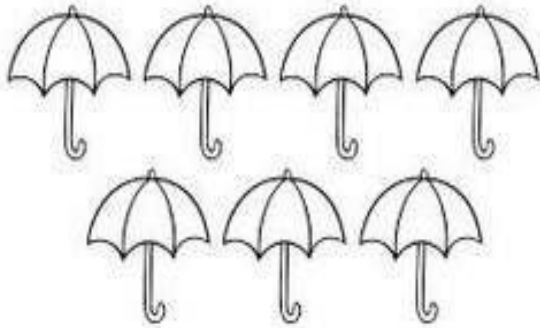



$$7-2= \boxed{5}$$




$$7-3= \square$$




$$7-1= \square$$













$$8-6= \square$$





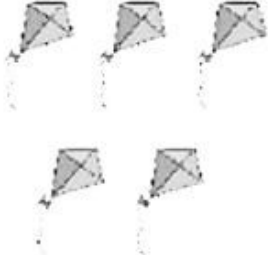


$$8-2= \square$$

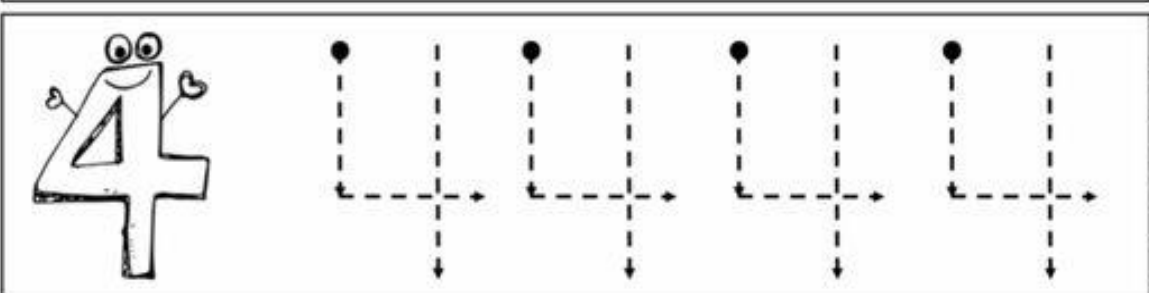
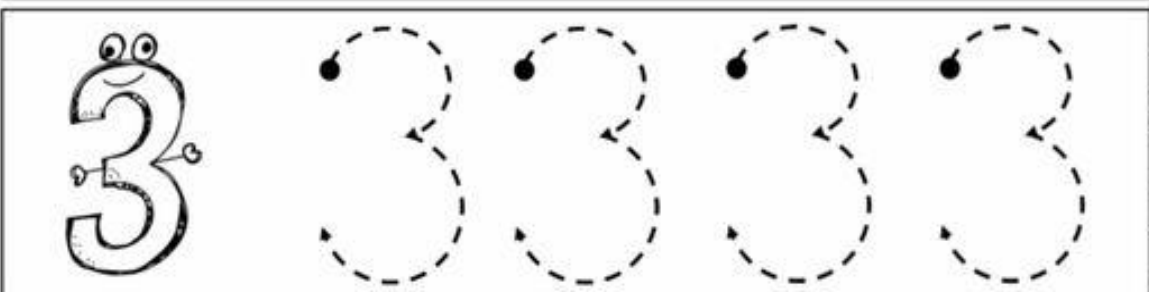
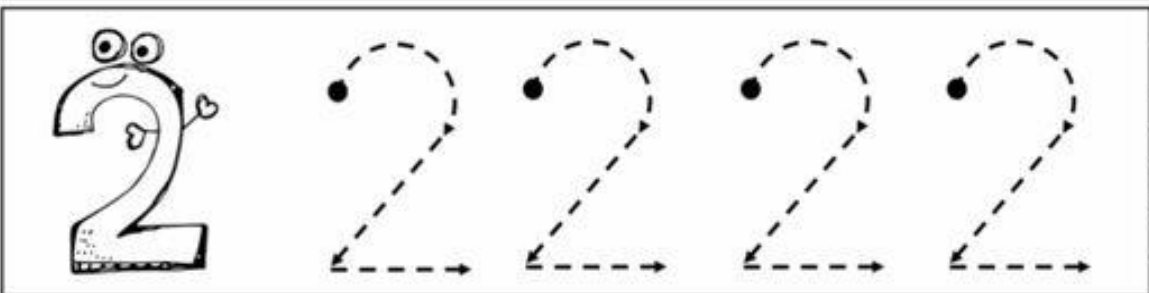
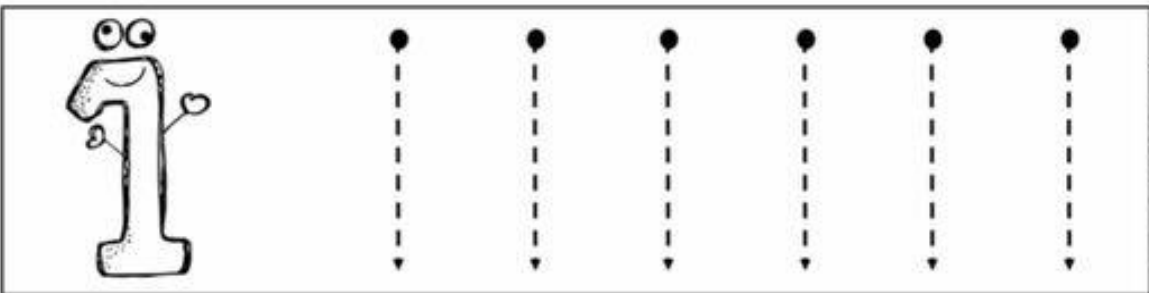
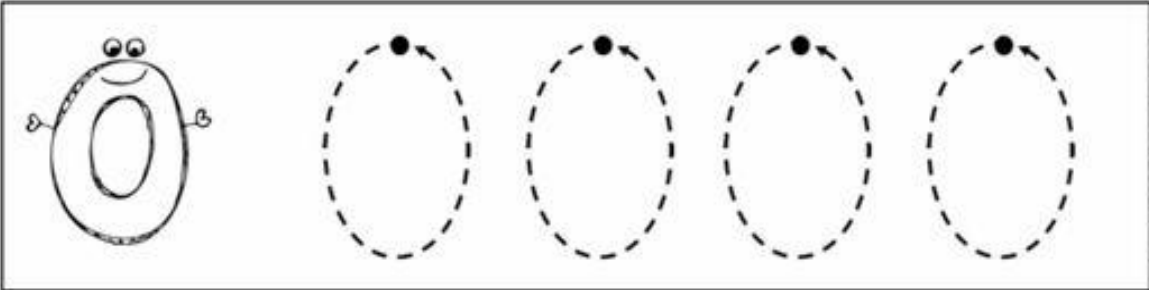


$$8-4= \square$$

	1	1	1	1	1
	2	2	2	2	2
	3	3	3	3	3
	4	4	4	4	4
	5	5	5	5	5
	6	6	6	6	6
	7	7	7	7	7
	8	8	8	8	8
	9	9	9	9	9
	10	10	10	10	10

	<p>1 1 1 1 1 1</p>
	<p>2 2 2 2 2 2</p>
	<p>3 3 3 3 3 3</p>
	<p>4 4 4 4 4 4</p>
	<p>5 5 5 5 5 5</p>






Number Trace



Name: _____

Trace the Pattern








Name: _____


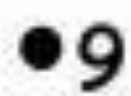

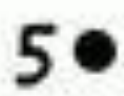
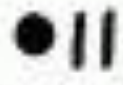
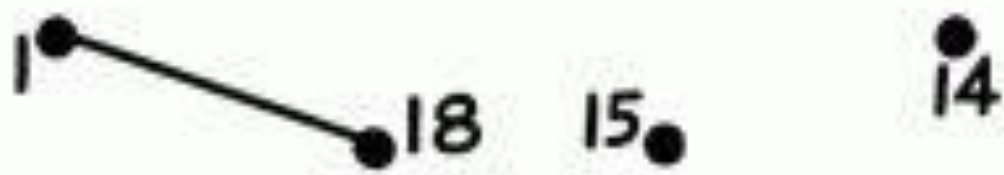
Fill Up the Bucket!

Fill up the bucket with sand by tracing the lines.









Name: _____

Time by the Hour

Directions: Write the time for each clock.



:00



:00



:00



:00



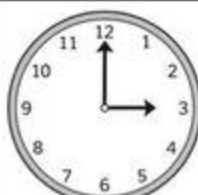
:00



:00



:00



:00



:00









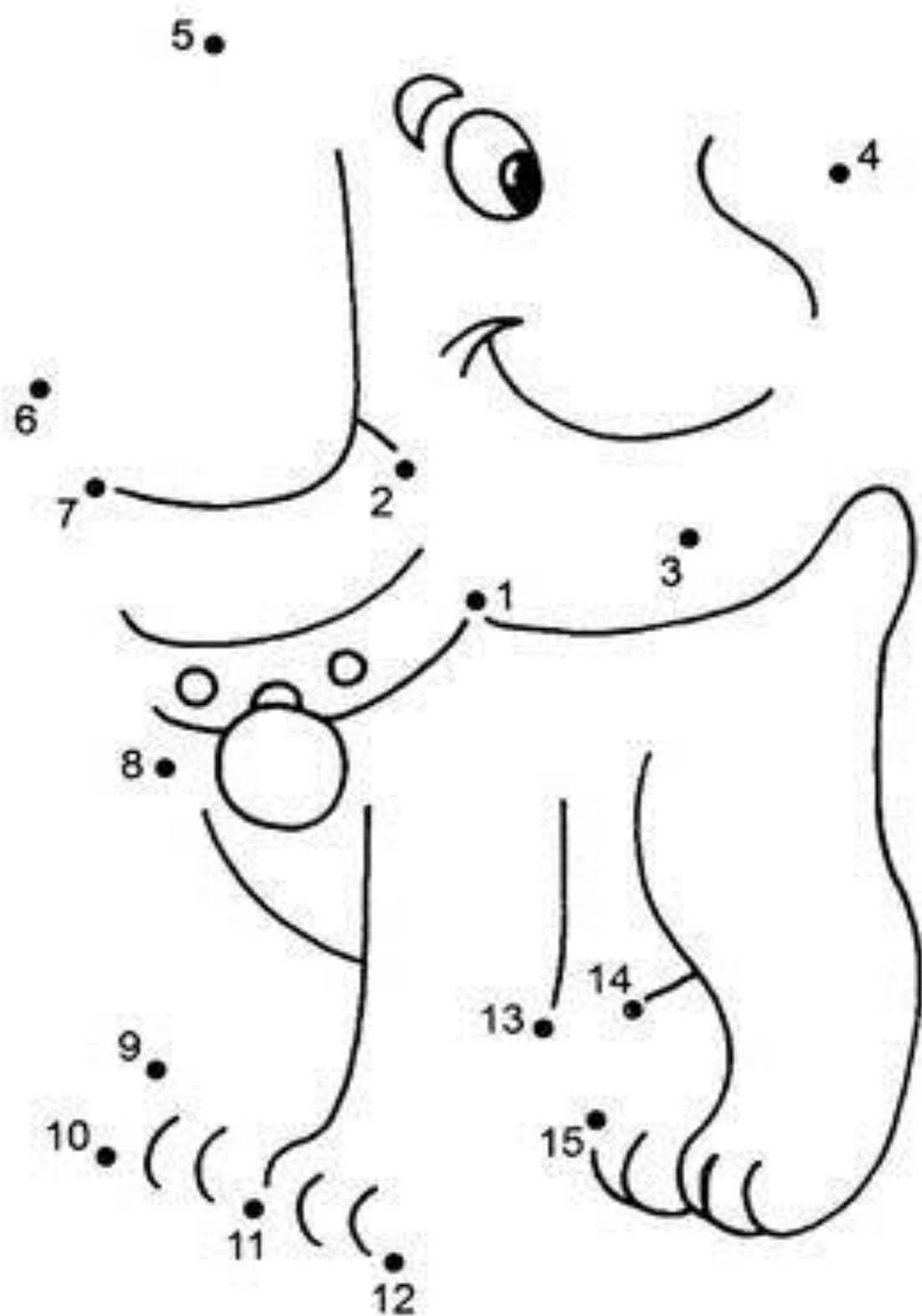
:00

Name: _____

Time Worksheet: Match clocks and times

What time is shown? Mark with X in the box of the correct time.

 <input type="checkbox"/> 6:00 <input type="checkbox"/> 7:00 <input type="checkbox"/> 8:00 <input type="checkbox"/> 9:00	 <input type="checkbox"/> 2:00 <input type="checkbox"/> 3:00 <input type="checkbox"/> 4:00 <input type="checkbox"/> 5:00
 <input type="checkbox"/> 7:00 <input type="checkbox"/> 8:00 <input type="checkbox"/> 9:00 <input type="checkbox"/> 10:00	 <input type="checkbox"/> 7:00 <input type="checkbox"/> 8:00 <input type="checkbox"/> 9:00 <input type="checkbox"/> 10:00
 <input type="checkbox"/> 11:00 <input type="checkbox"/> 12:00 <input type="checkbox"/> 13:00 <input type="checkbox"/> 14:00	 <input type="checkbox"/> 1:00 <input type="checkbox"/> 2:00 <input type="checkbox"/> 3:00 <input type="checkbox"/> 4:00



Name:

Draw the short hand to show the time.



11:00



8:00




3:00



1:00



4:00



9:00



7:00



2:00

By Learning Pages 2015