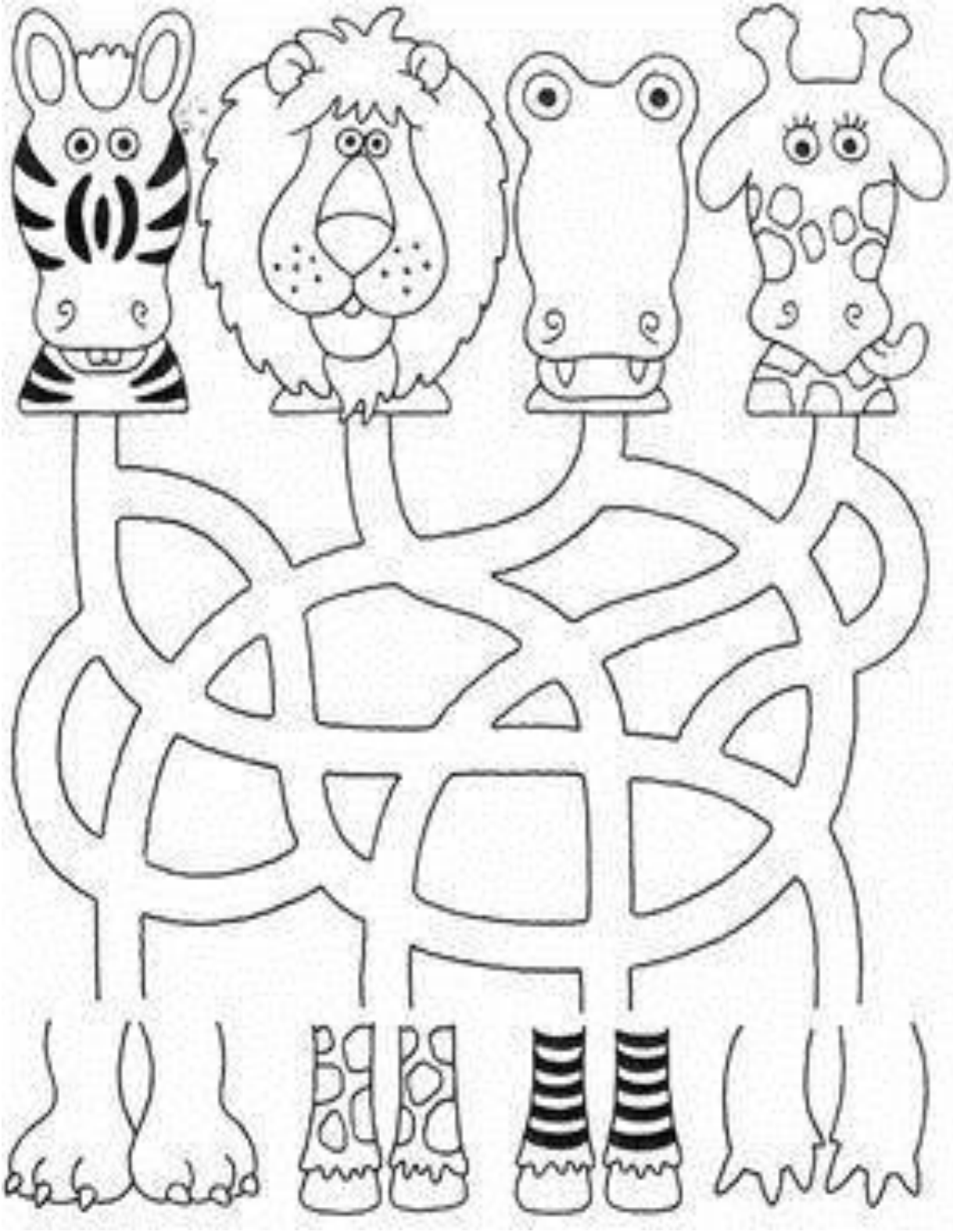

Missing Numbers

1 2 3 4 5 6 7 8 9 10

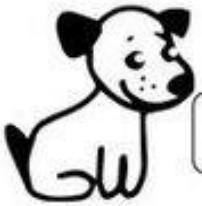

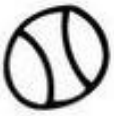

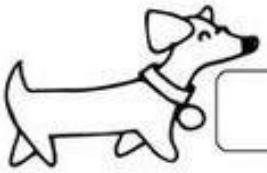

1 ☐
☐
☐ 5 ☐ 7 ☐
9 ☐

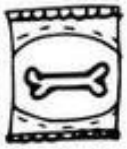

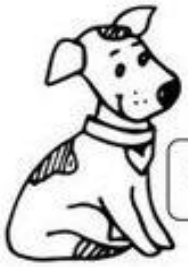

☐ 2
☐
4 ☐ 6 ☐ 8
☐ 10

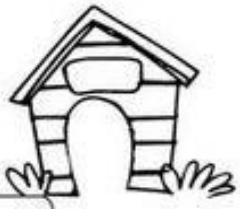

1 ☐
☐
☐ ☐ ☐ ☐ ☐
☐ 10

Name: _____

Beach Pattern Tracing

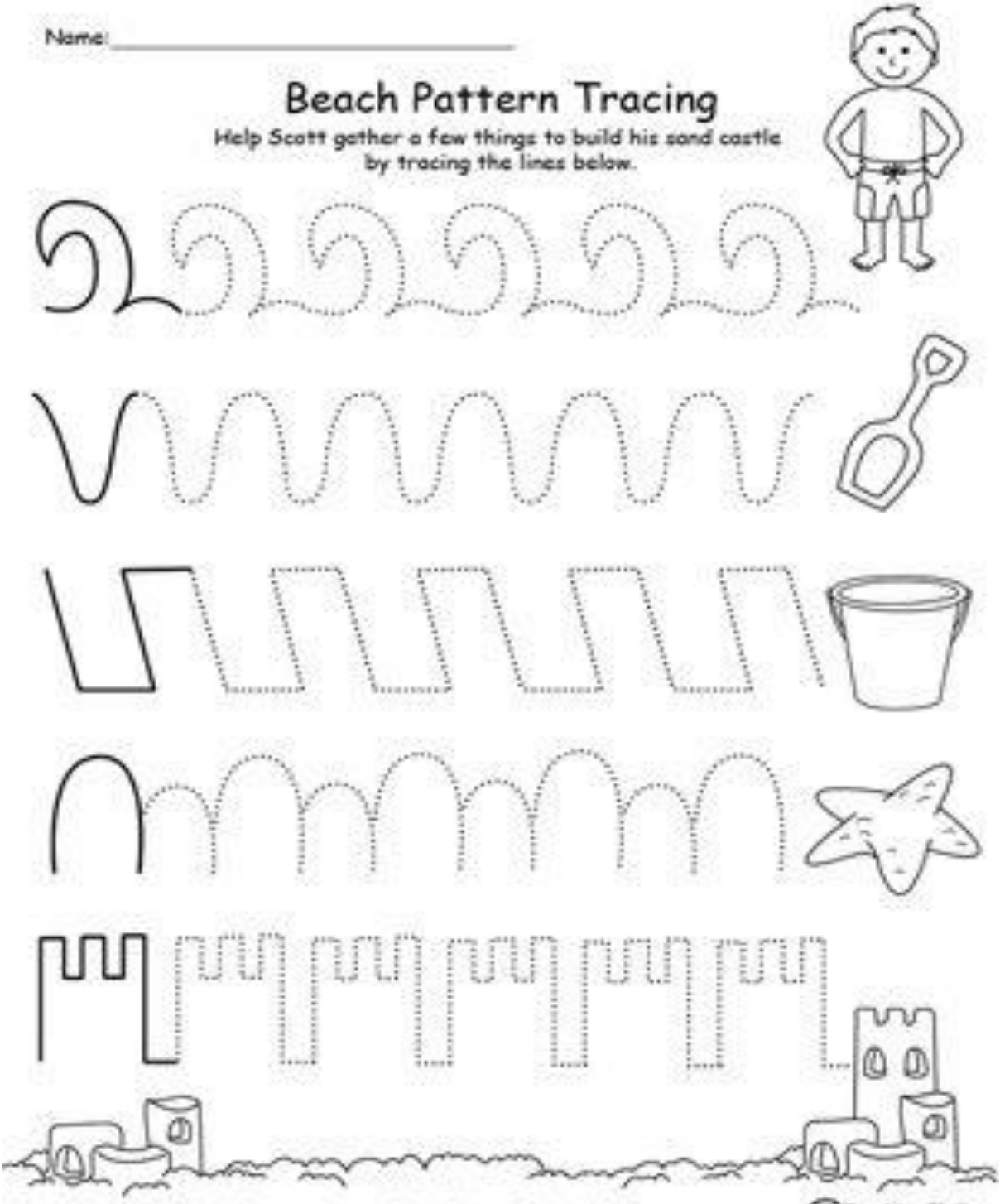

Help Scott gather a few things to build his sand castle by tracing the lines below.

Copyright www.myteachingstation.com

Early Childhood Educational Resources

Teaching Station

Pencil Control Workbook

Brainy Maze

Name: _____

Monday: ☐ I looked for spots to fix ☐ I did my best

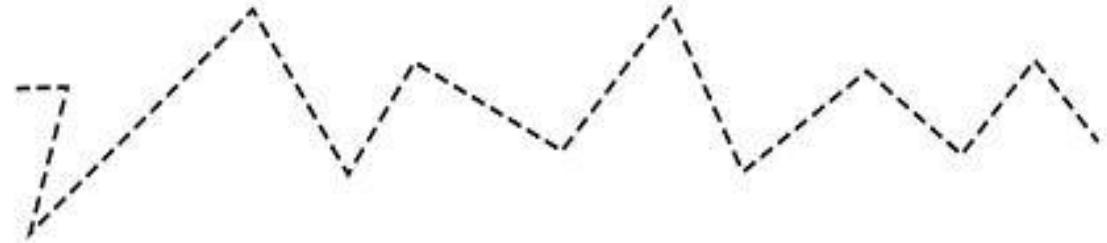

Tuesday: ☐ I looked for spots to fix ☐ I did my best

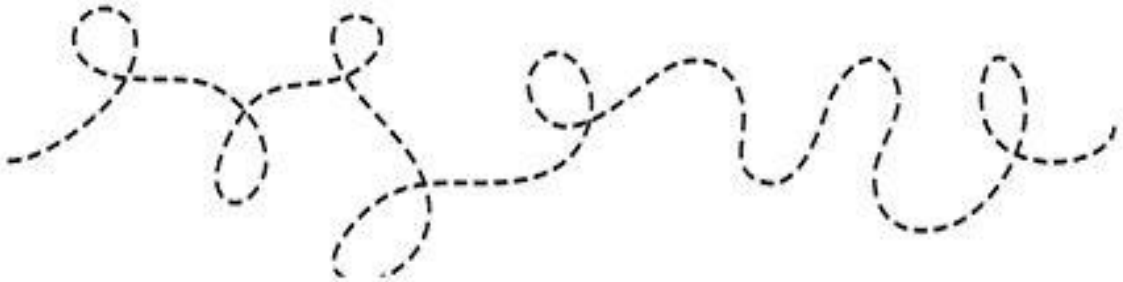

Wednesday: ☐ I looked for spots to fix ☐ I did my best

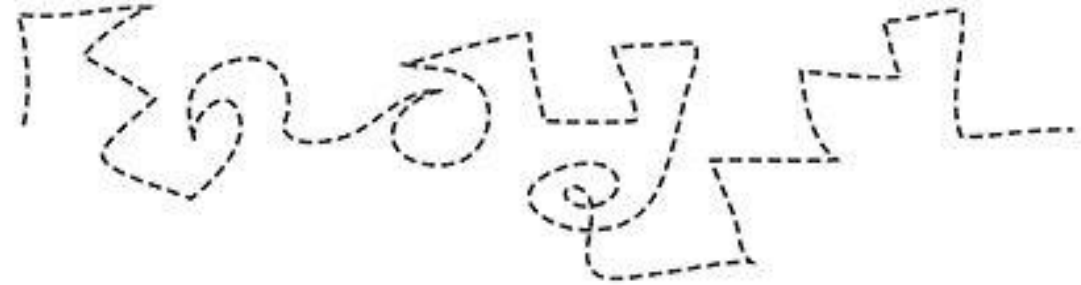

Thursday: ☐ I looked for spots to fix ☐ I did my best

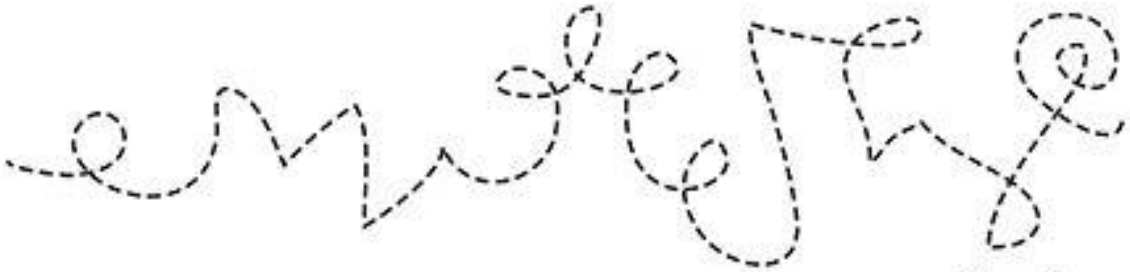

www.BrainyMaze.com

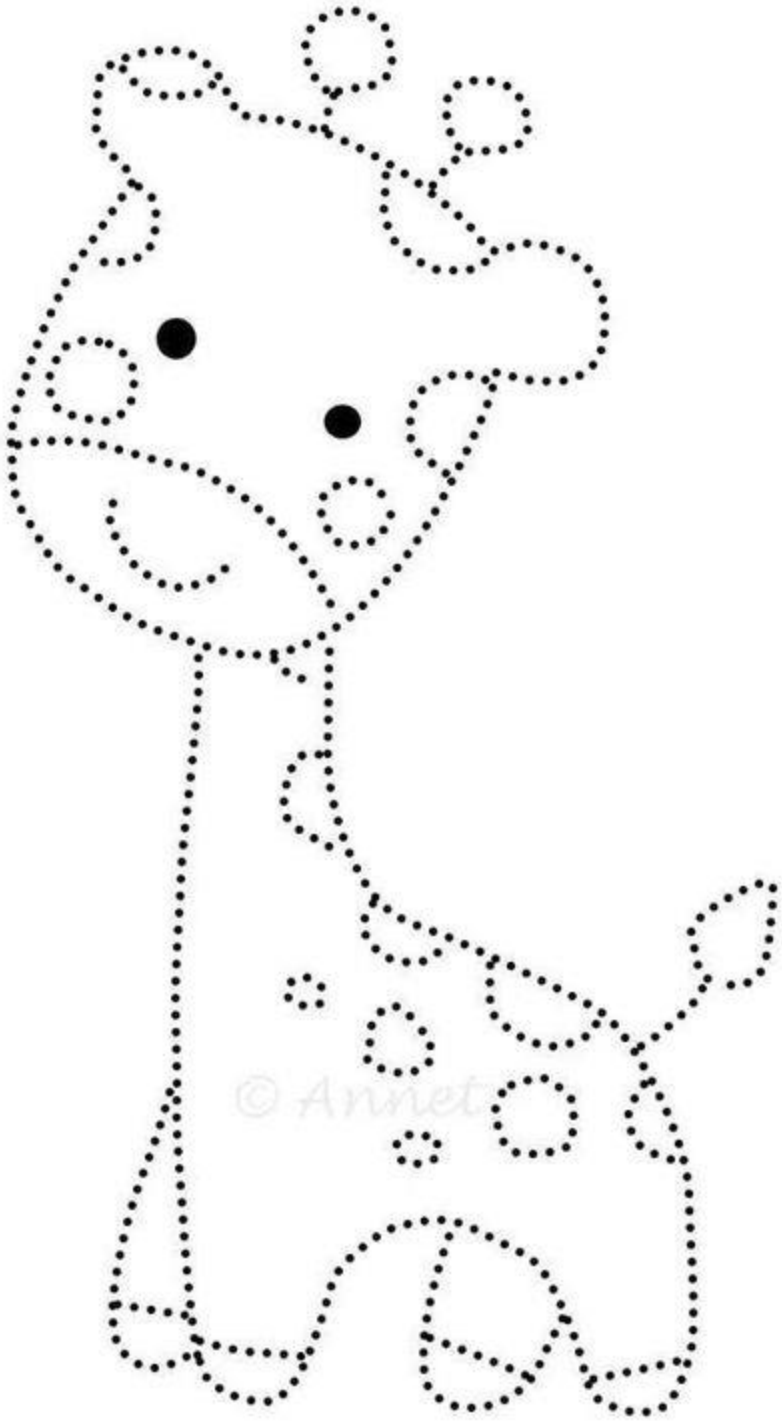

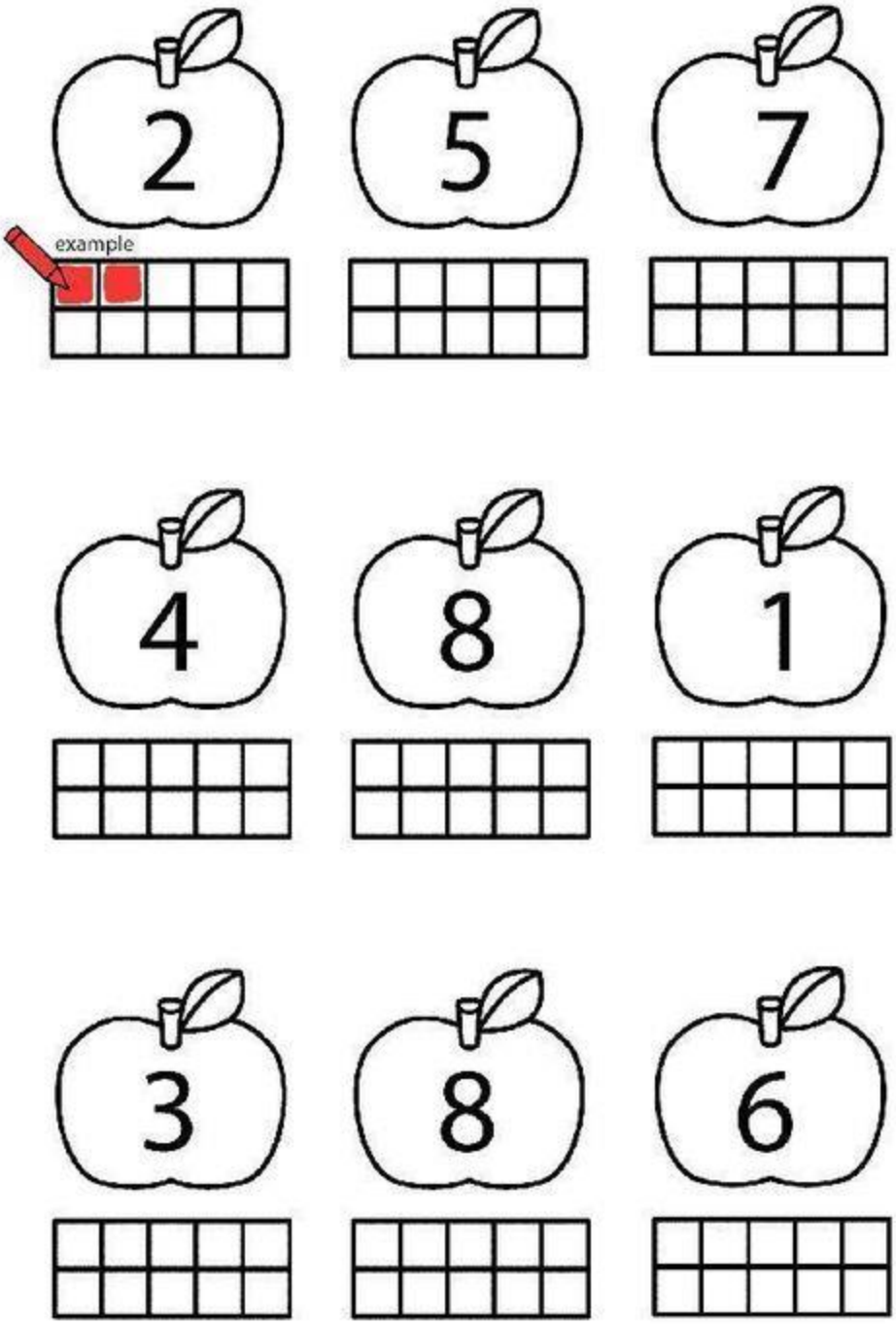
2
5
7
example
4
8
1
3
8
6

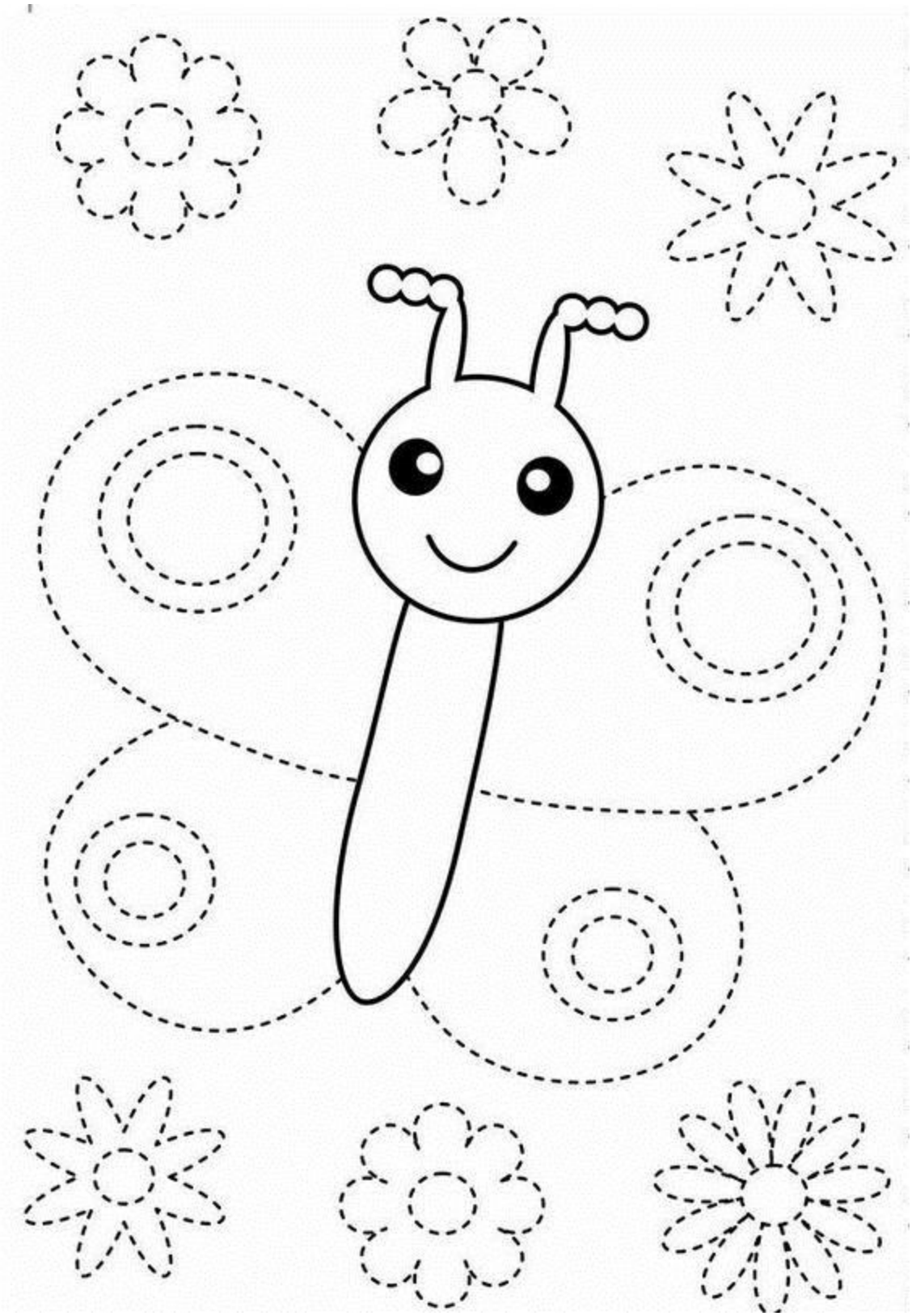

Name: _____

Picture Addition

Count, add and write the correct number in the box

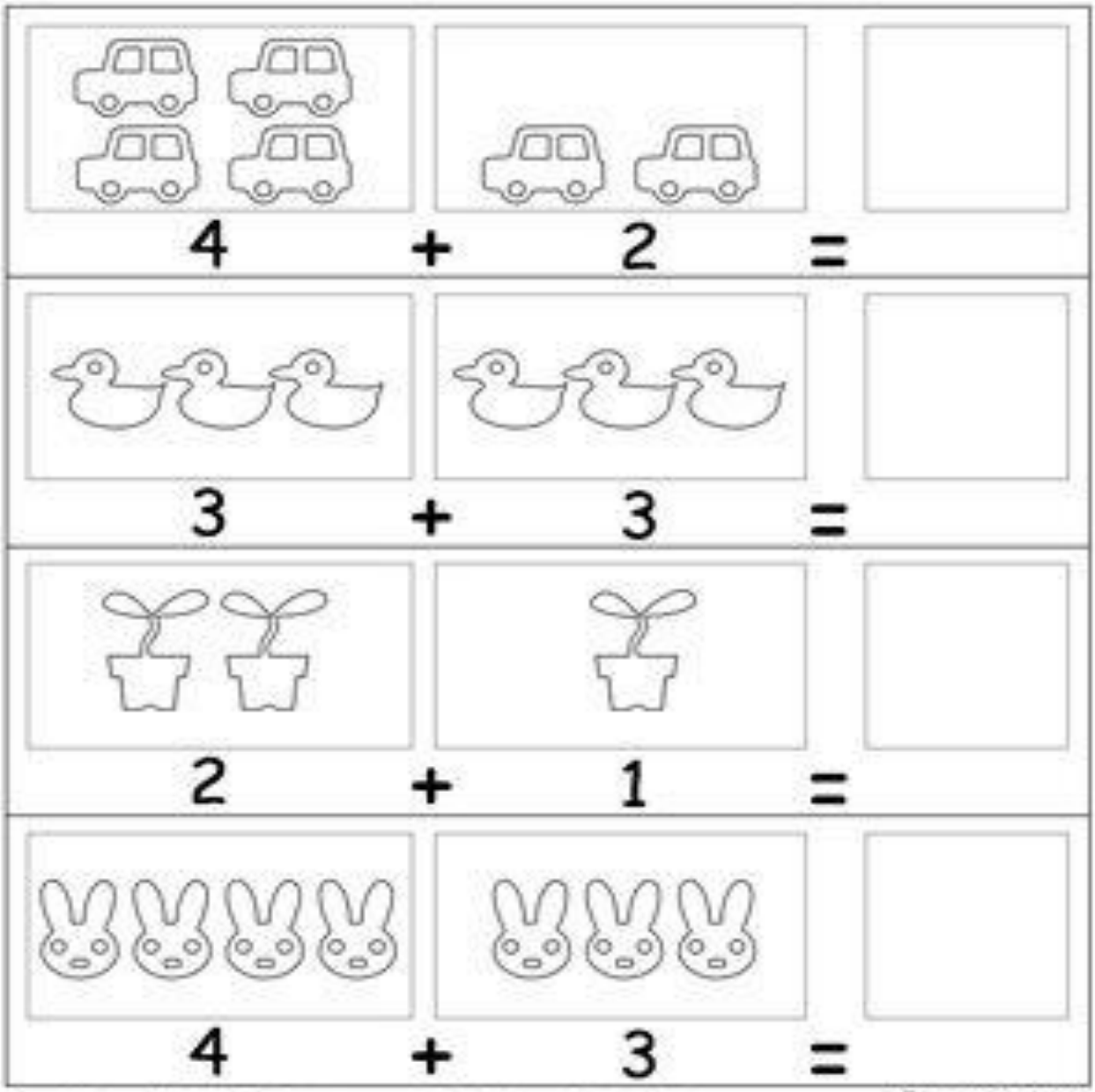

Copyright www.myteachingstation.com

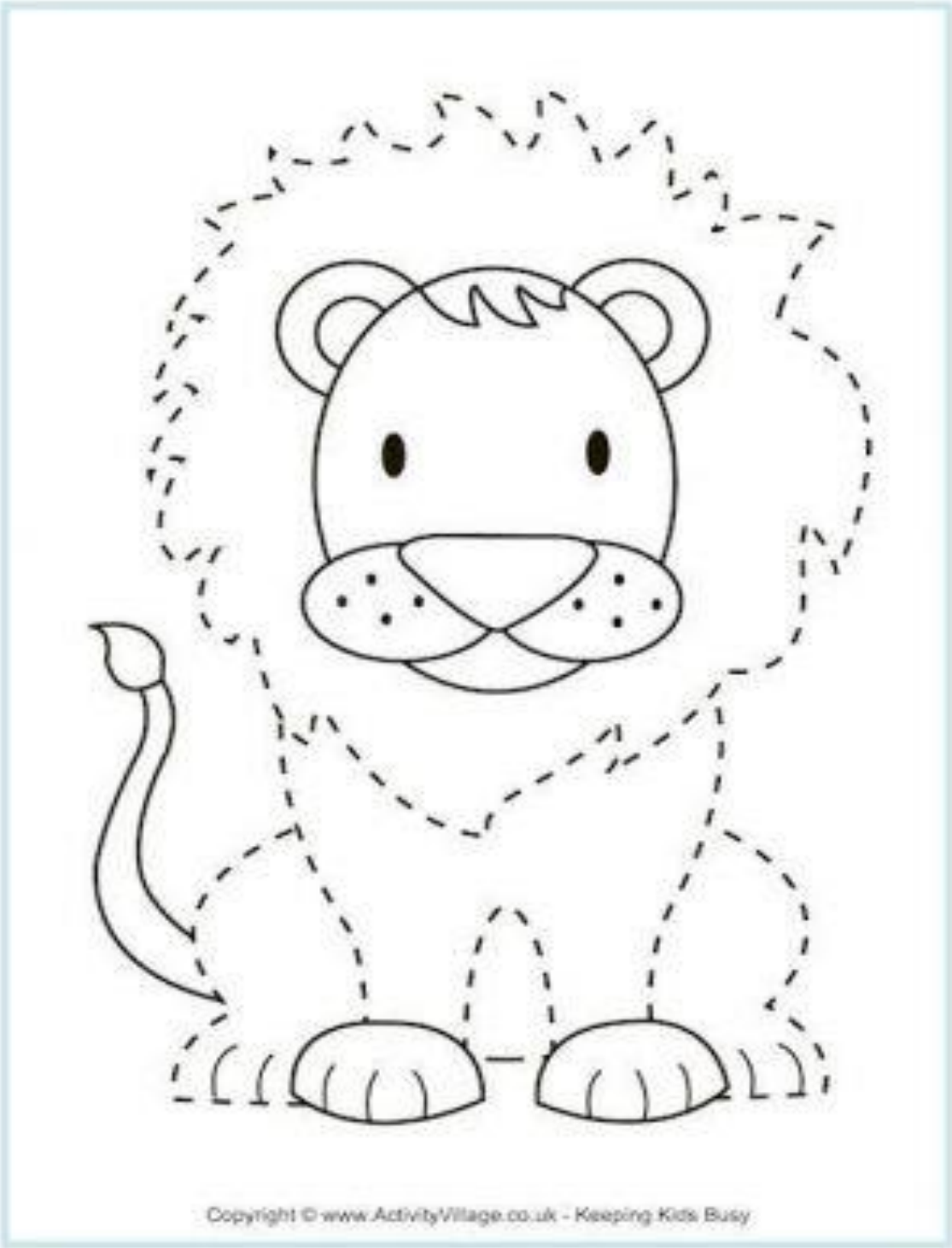

Užduotis surinko : mokytoja Violeta Zainčkovskaja